Measuring Lines

Can you use your ruler to measure these lines, to the nearest centimetre (cm)?

1.

2.

3.

4.

5.

How tall are they? Measure them to the nearest half cm.

6.

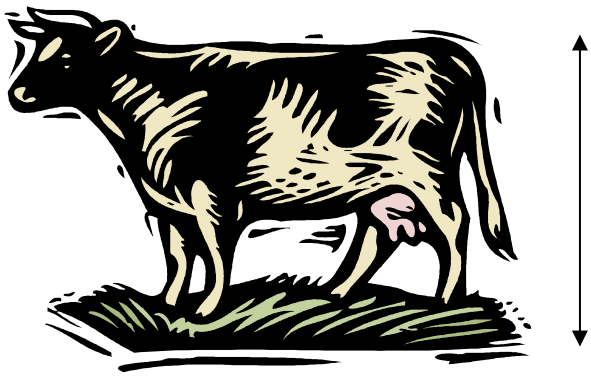

7.

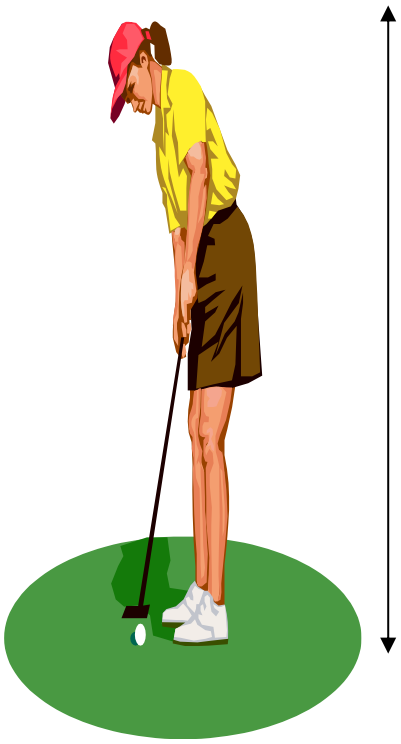

8.

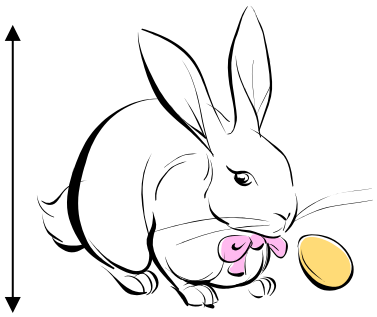

Measuring Lines

Can you use your ruler to measure these lines, to the nearest half centimetre (cm)?

1.

2.

3.

4.

5.

How tall are they? Measure them to the nearest half cm.

6.

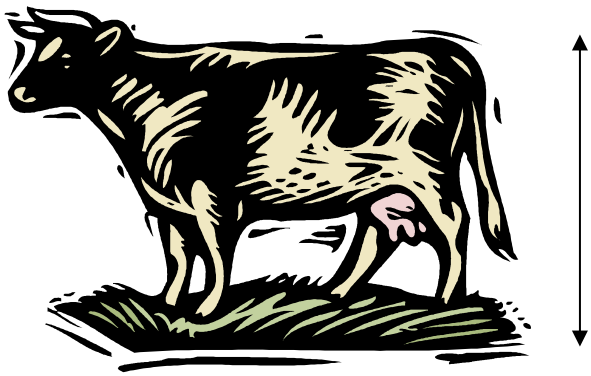

7.

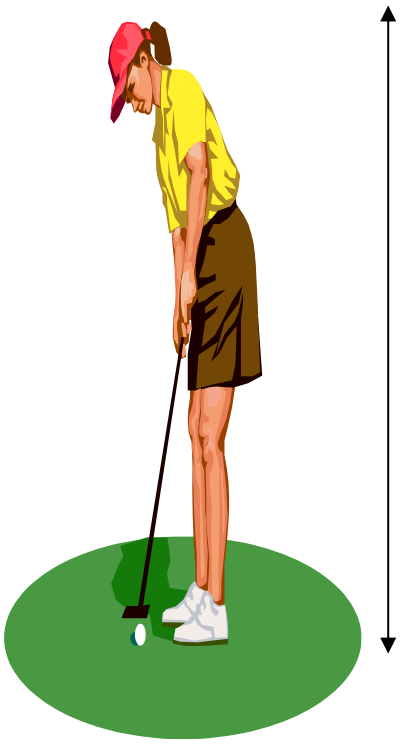

8.

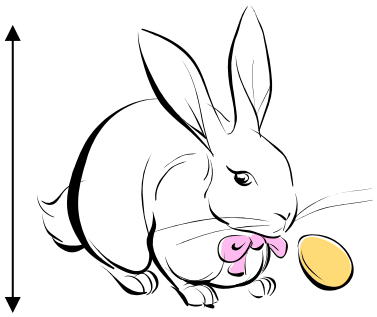

Measuring Lines

Can you use your ruler to measure these lines, to the nearest half centimetre (cm)?

1.

2.

3.

4.

5.

How tall are they? Measure them in millimetres (mm).

6.

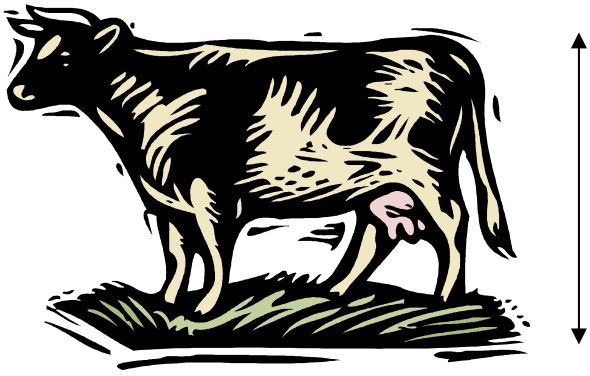

7.

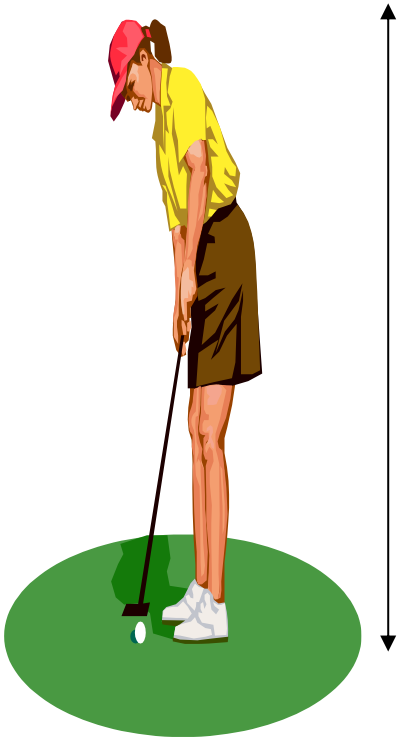

8.

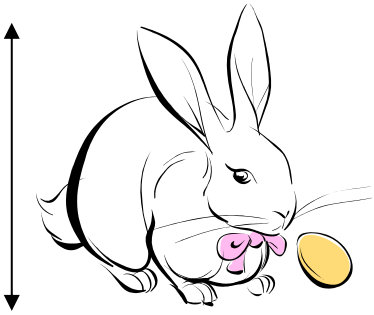