Tell the Time: Writing the Time

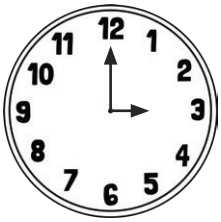

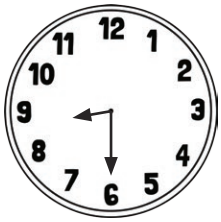

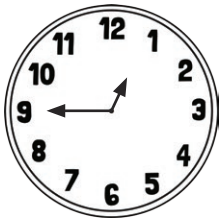

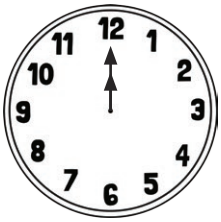

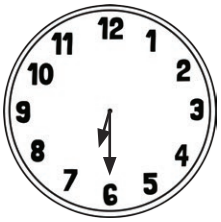

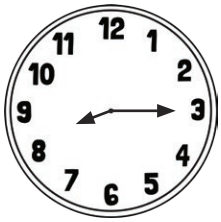

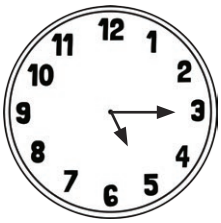

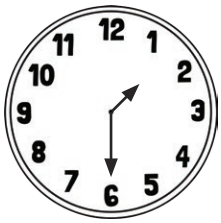

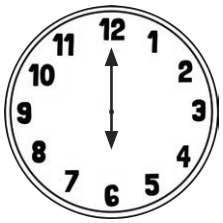

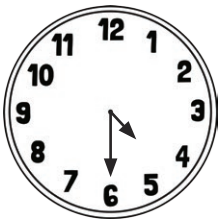

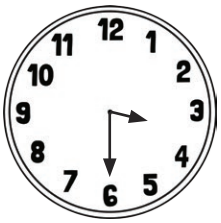

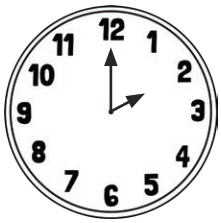

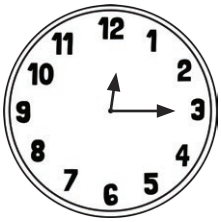

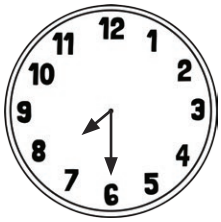

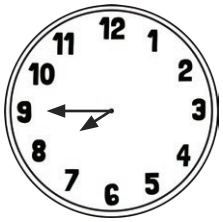

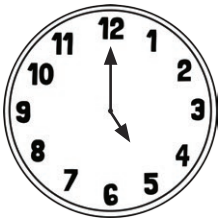

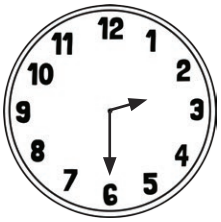

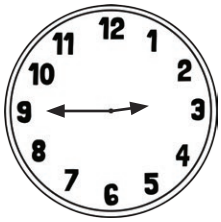

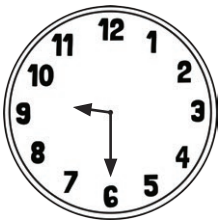

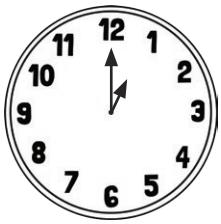

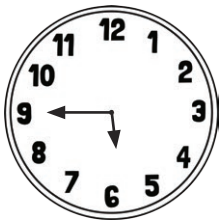

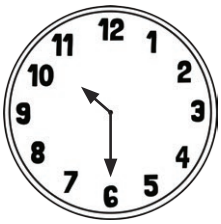

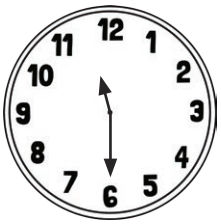

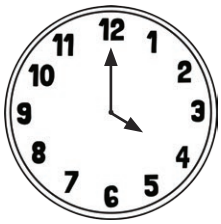

Write the time shown on each clock.

visit twinkl.com

Tell the Time: Drawing the Time

Draw the time on each clock.

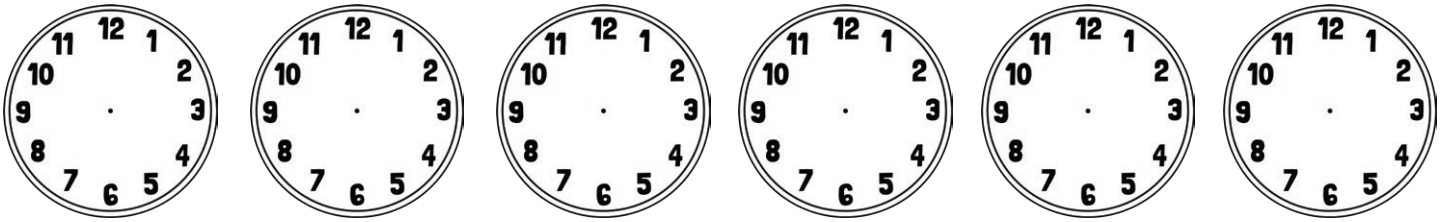

9 o'clock | half past 3 | 6 o'clock | half past 4 | quarter past 2 | half past 1

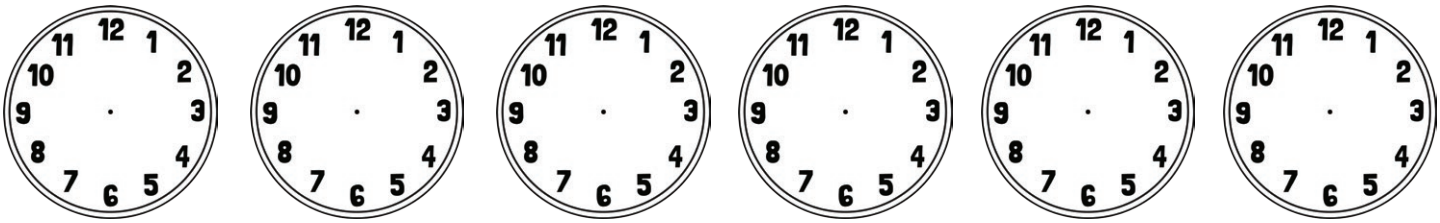

quarter to 11 | 11 o'clock | half past 2 | 5 o'clock | quarter past 1 | half past 5

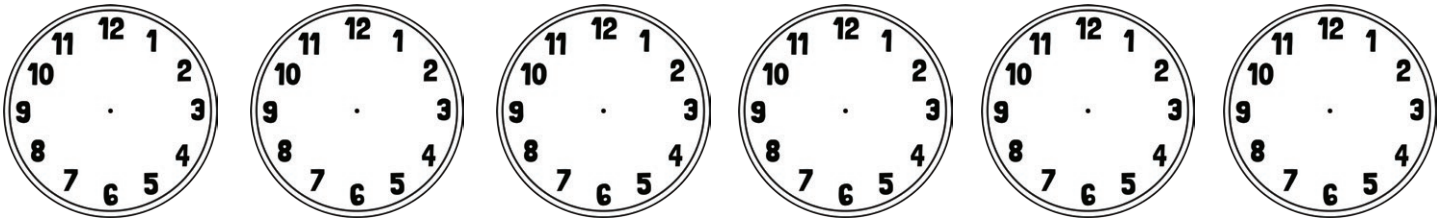

quarter to 8 | 3 o'clock | half past 6 | quarter to 1 | half past 7 | quarter past 8

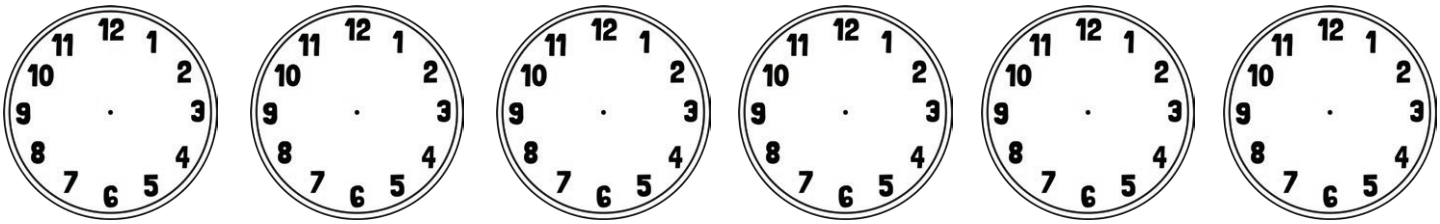

10 o'clock | half past 12 | quarter past 11 | quarter to 4 | half past 6 | 2 o'clock

visit twinkl.com

Tell the Time: Writing the Time
Answers

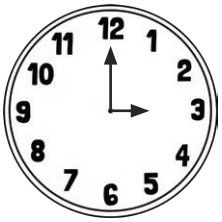
3 o'clock

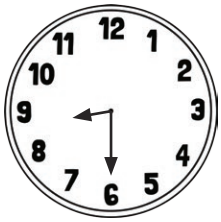
half past 8

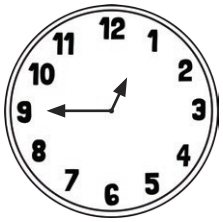
quarter to 1

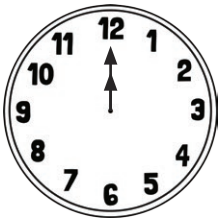
12 o'clock

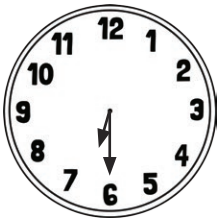
half past 6

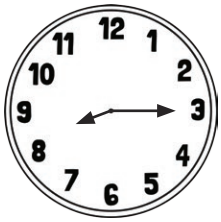
quarter past 8

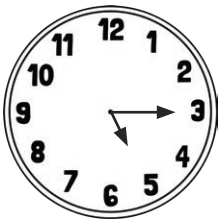
quarter past 5

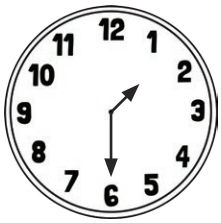
half past 1

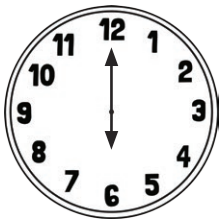
6 o'clock

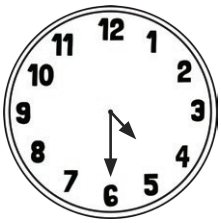
half past 4

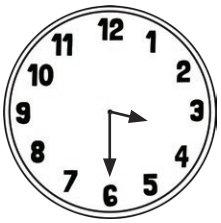
half past 3

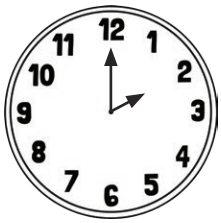
2 o'clock

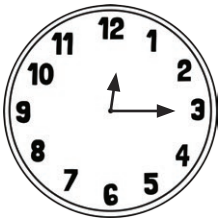
quarter past 12

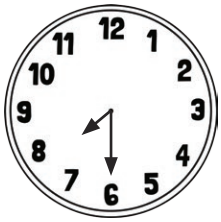
half past 7

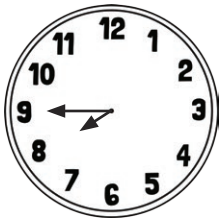
quarter to 8

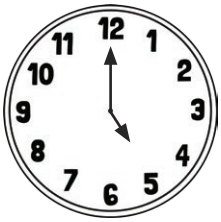
5 o'clock

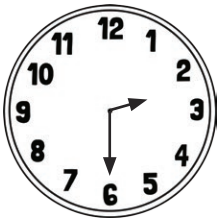
half past 2

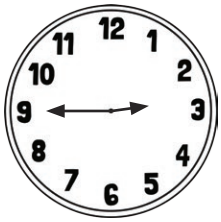
quarter to 3

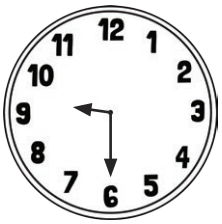
half past 9

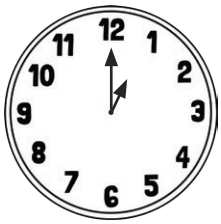
1 o'clock

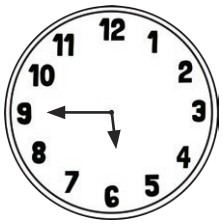
quarter to 6

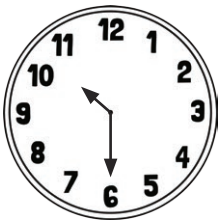
half past 10

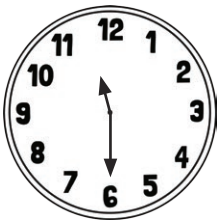
half past 11

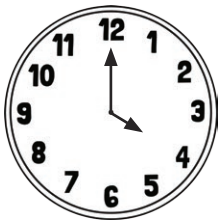
4 o'clock

Tell the Time: Drawing the Time
Answers

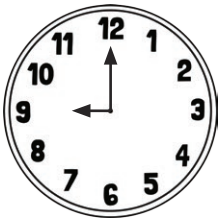
9 o'clock

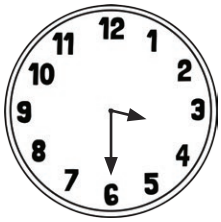
half past 3

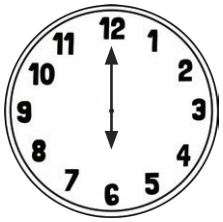
6 o'clock

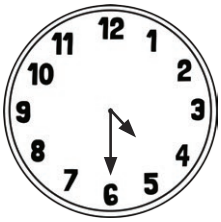
half past 4

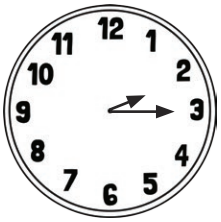
quarter past 2

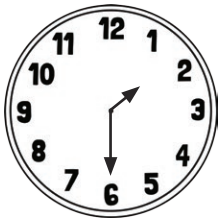
half past 1

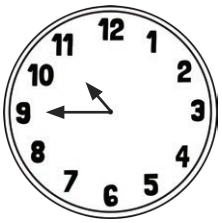
quarter to 11

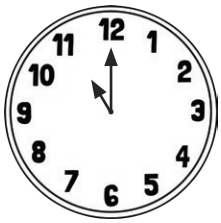
11 o'clock

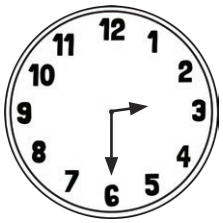
half past 2

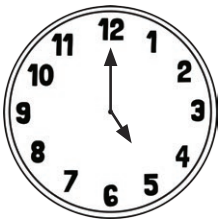
5 o'clock

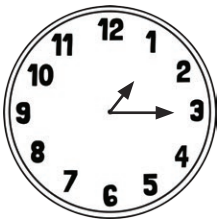
quarter past 1

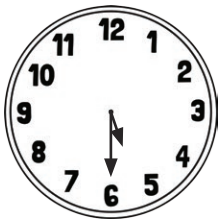
half past 5

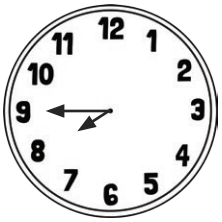
quarter to 8

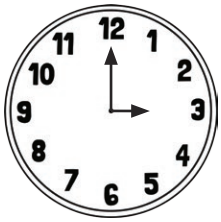
3 o'clock

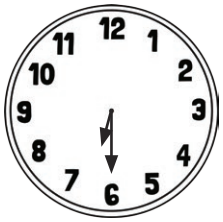
half past 6

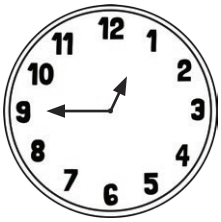
quarter to 1

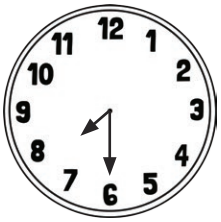
half past 7

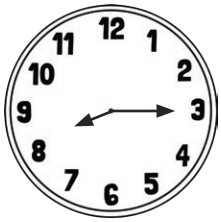
quarter past 8

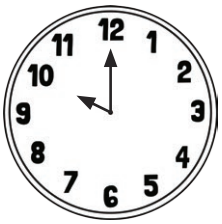
10 o'clock

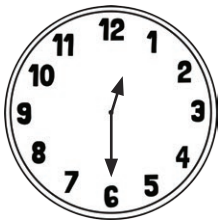
half past 12

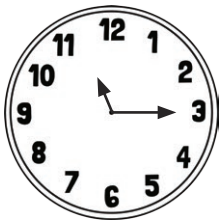
quarter past 11

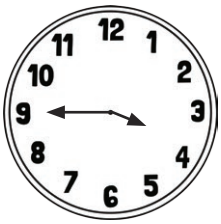
quarter to 4

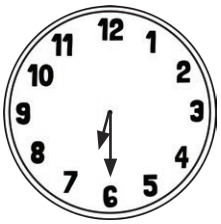
half past 6

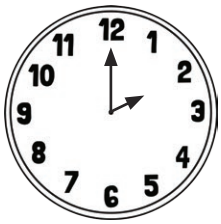
2 o'clock