Monday's Maths

Add or subtract multiples of ten

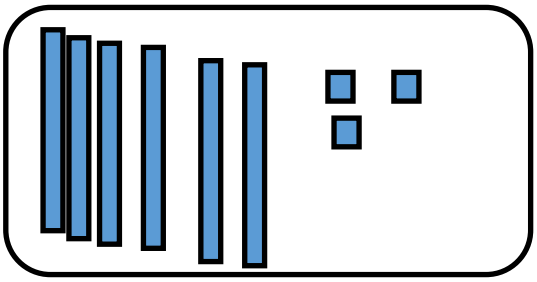

+

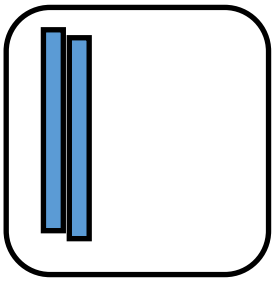

=

86

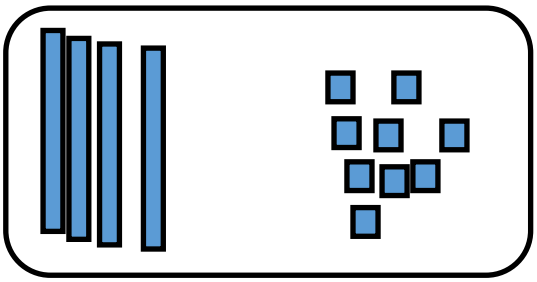

+

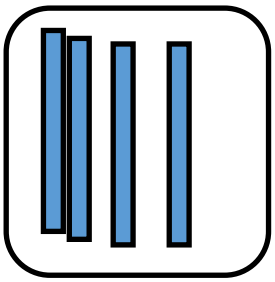

=

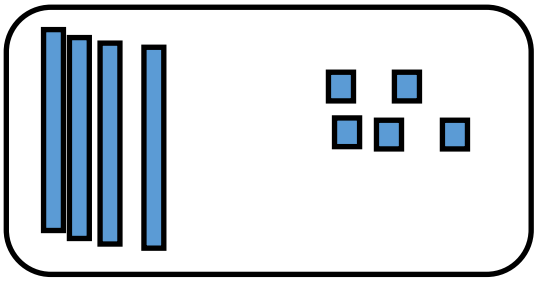

+

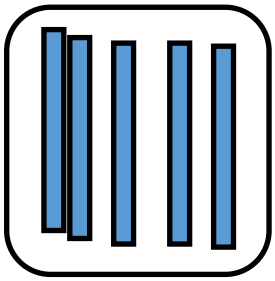

=

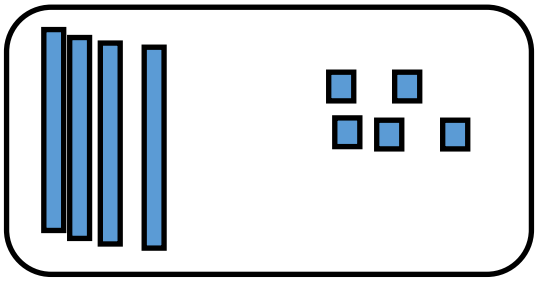

-

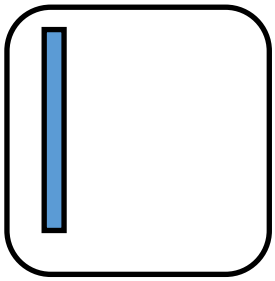

=

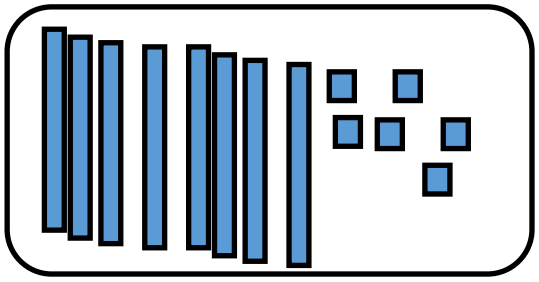

-

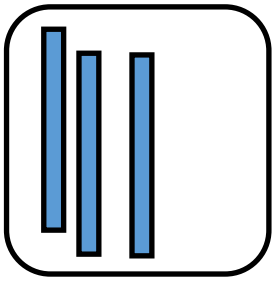

=

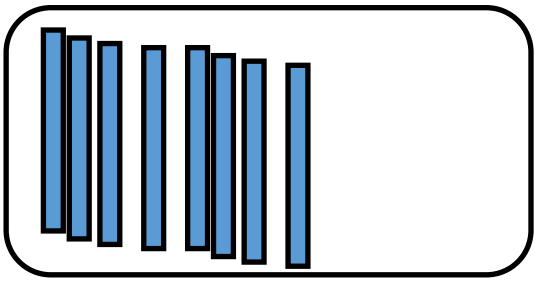

+

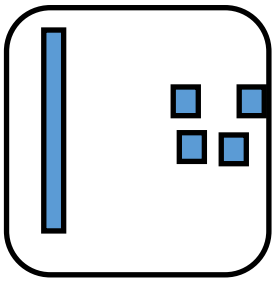

=

Tuesday's Maths
Add or subtract multiples of ten.

14 + 20 =

35 + 50 =

16 + 80 =

45 + 10 + 20 =

50 + 50 + 13 =

69 - 10 =

29 - 20 =

76 - 50 =

92 - 40 =

110 - 50 =

Wednesday's Maths

Add or subtract the multiples of 10 written.

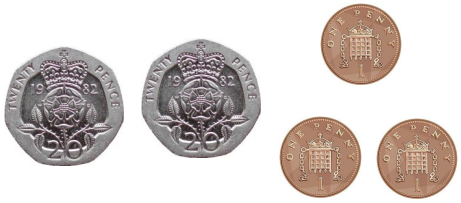

The money take away 30p is ...

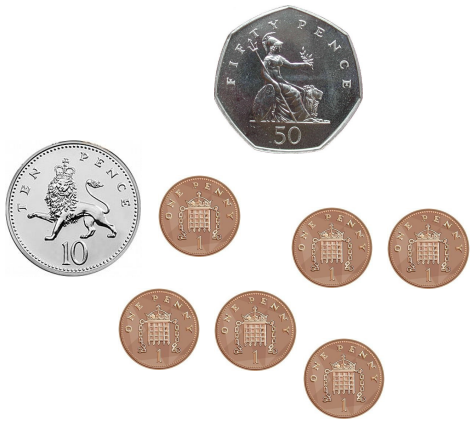

...adding 30p to the money equals ...

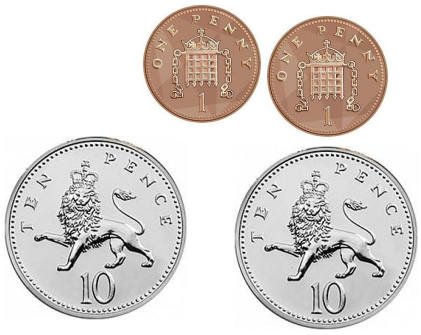

...adding 70p to the money equals ...

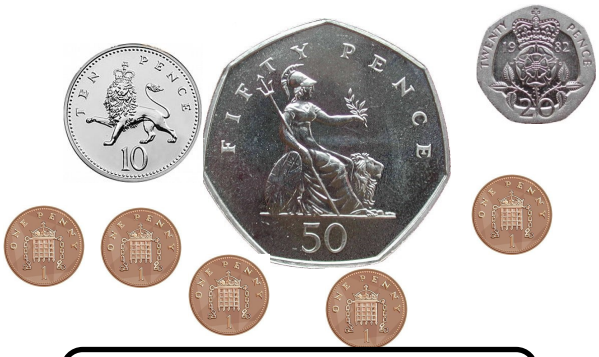

Take 40p away from the money and you get ....

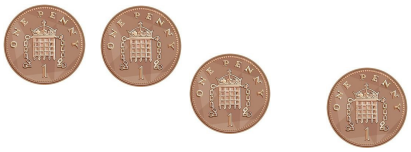

Add 2 50p coins to the money and you get ...

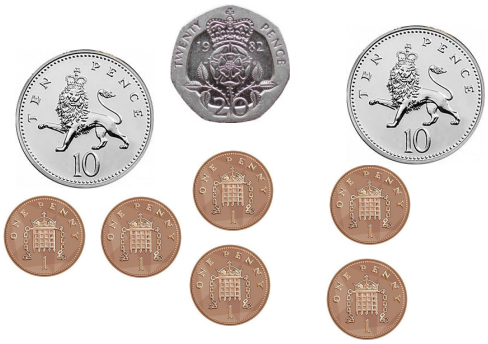

Take 40p away from the money to get ...

Thursday's Maths

The number 30 has been added or subtracted from the money. Match it to an answer.

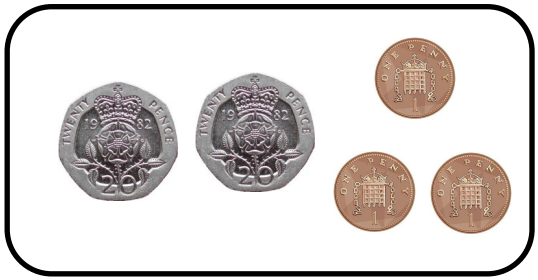

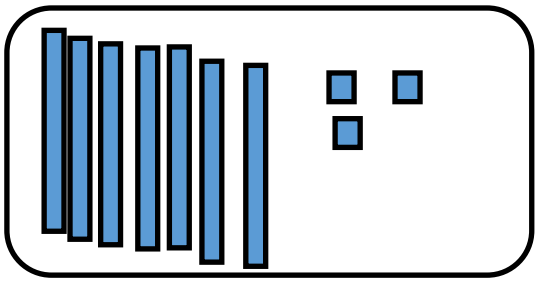

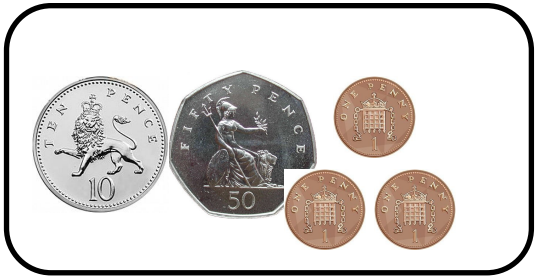

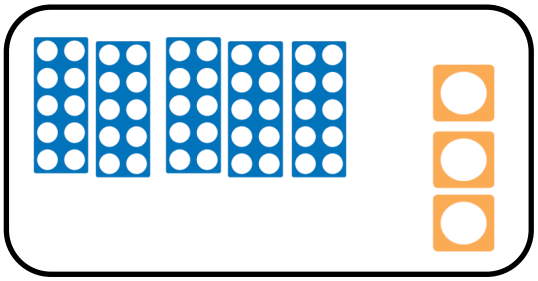

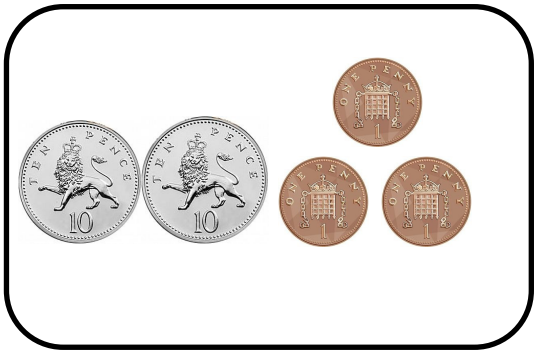

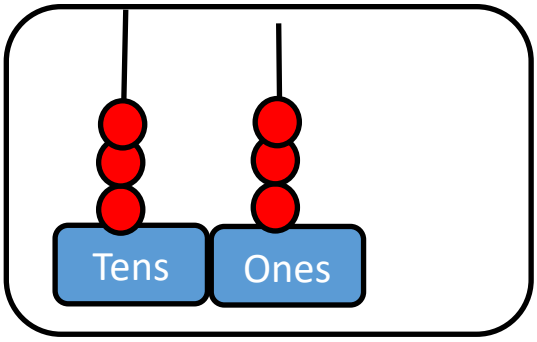

Put the correct sign (+ or -) in the box.

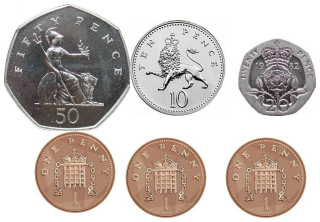

50p = 33p

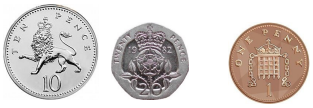

20p = 13p

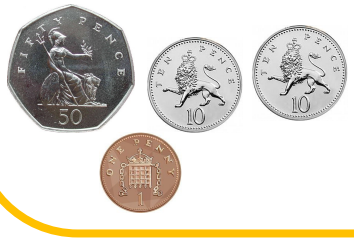

20p = 93p

Friday's Maths

Watch the video on comparing money

https://www.bbc.co.uk/bitesize/articles/zjxmxyc

Complete page 3 of activity 3 which is below.

Money Madness

Write in the correct symbol (< > =) to make the calculations below correct.

22p		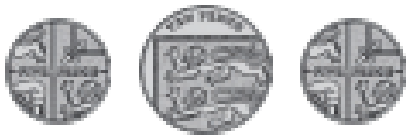
30p		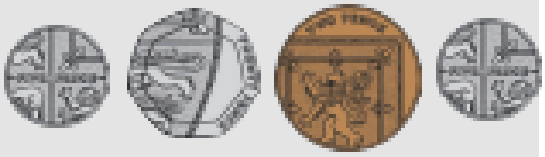
29p		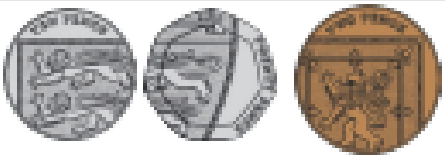
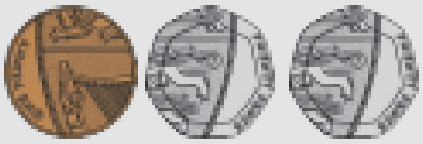		41p
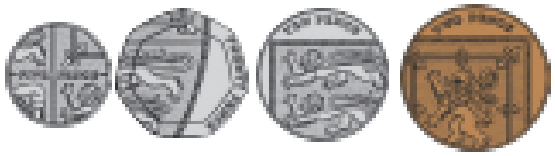		39p
26p		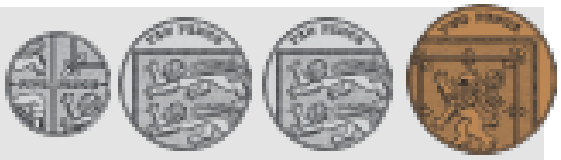
34p		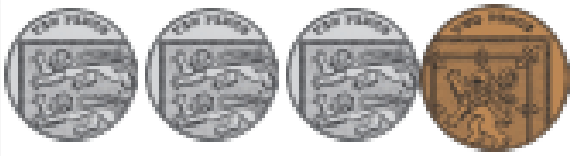
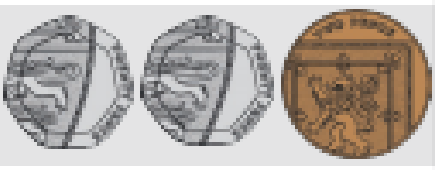		42p