Friday 22nd January Maths Year 4

Multiplying by 3-digits by 1-digit.

Today we are going to multiply 3-digits by 1-digit. Please look at the INPUT PDF and complete the warm up activities.

Task 1: Complete the calculation to match each image.

a)

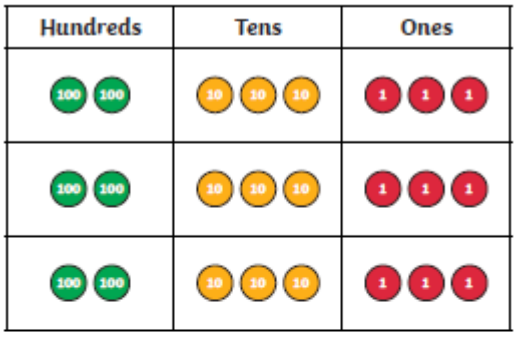

			H	T	O	
			2	3	3	
	×				3	

b)

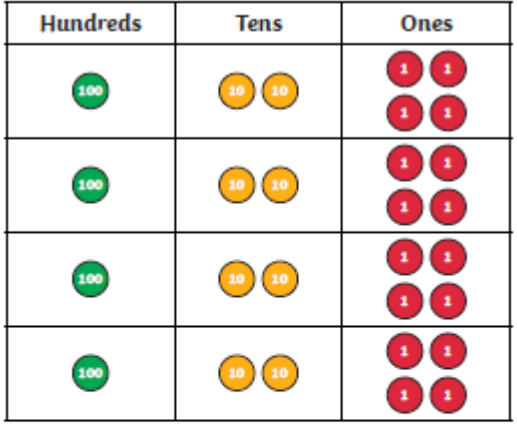

			H	T	O	
	×					

c)

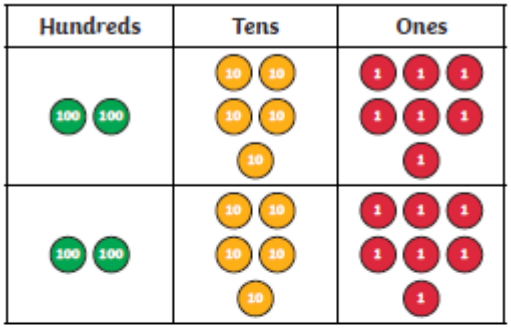

			H	T	O	
	×					

d)

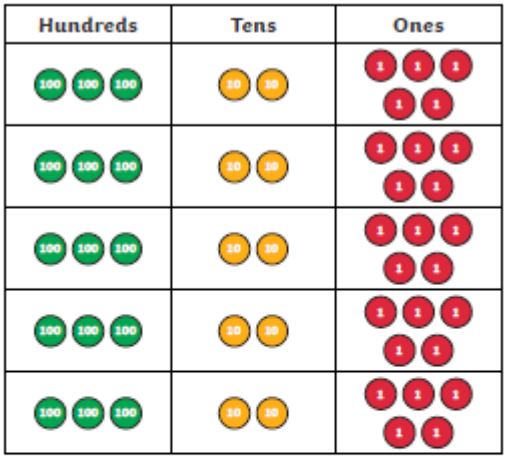

			H	T	O	
	×					

Task 2: Use column multiplication to find the answer to these calculations.

458 × 6 = ☐

			H	T	O	
	×					

981 × 3 = ☐

			H	T	O	
	×					

5 × 670 = ☐

			H	T	O	
	×					

2 × 808 = ☐

			H	T	O	
	×					

Task 3: Challenge: Which of these calculations is nearest 5000? Prove it and explain how you now.

453 × 9 = ☐

499 × 8 = ☐

851 × 6 = ☐