Counting in Thirds

Lesson 12

In Focus

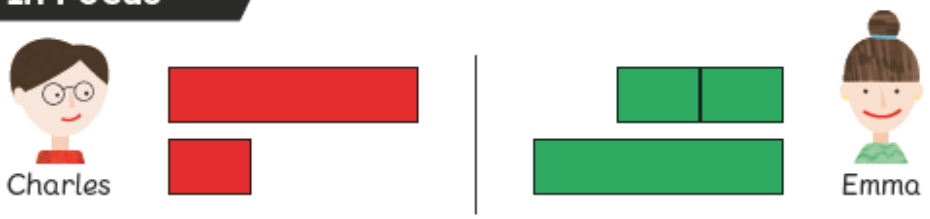

Who has more?

Let's Learn

1

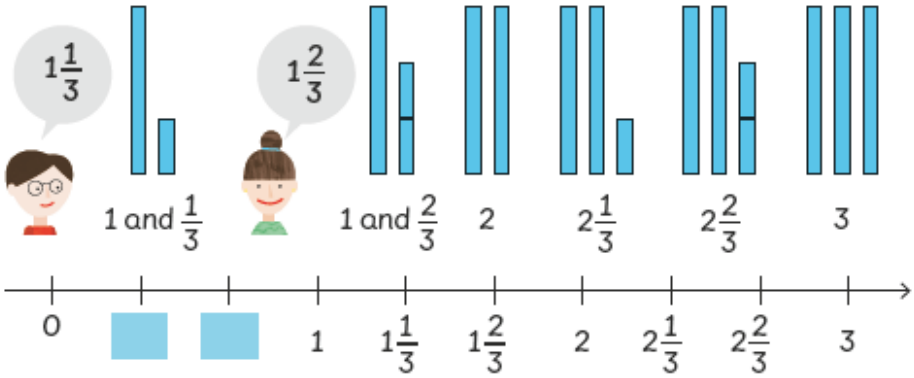

2

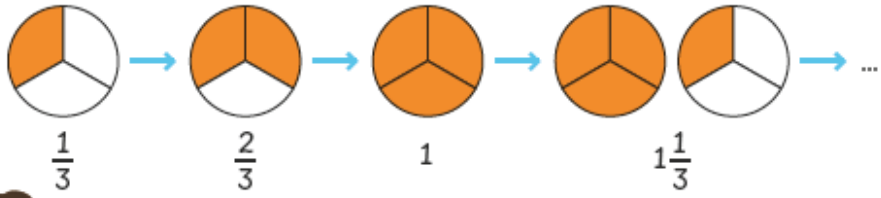

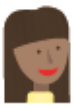

Keep on adding $\frac{1}{3}$.

Count to 10 in thirds.

Guided Practice

1

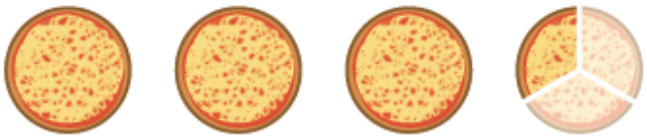

How many pizzas are there?

2 (a)

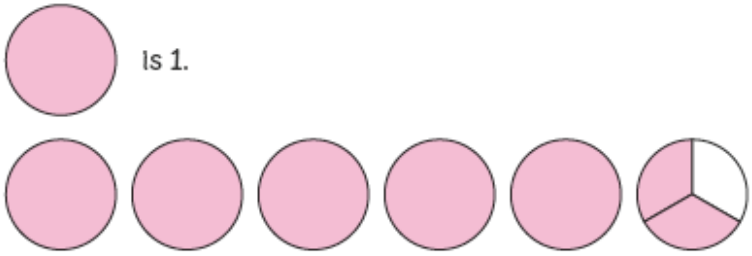

is 1.

is ☐.

(b)

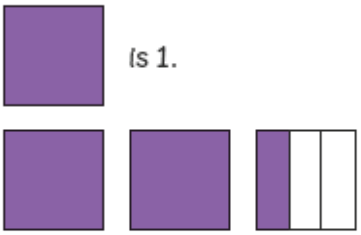

is 1.

is ☐.

3

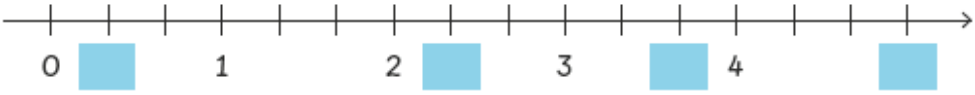

What are the missing numbers?

4 Complete the number pattern.

1, $1\frac{1}{3}$, $1\frac{2}{3}$, 2, $2\frac{1}{3}$, ☐, 3, ☐, ☐, 4, $4\frac{1}{3}$, $4\frac{2}{3}$, ☐

Complete Worksheet **12** – Page **115 – 116**

Name: _____ Class: _____ Date: _____

Worksheet 12

Counting in Thirds

1 How many pieces are there?

(a)

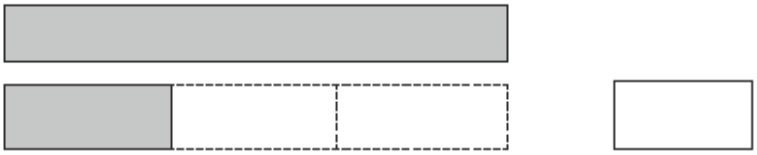

(b)

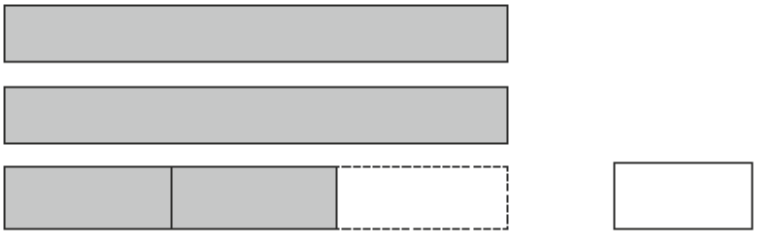

(c)

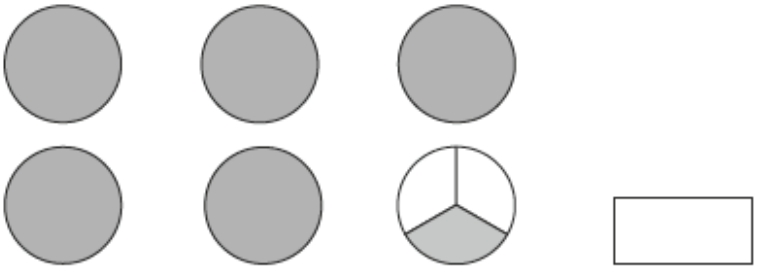

(d)

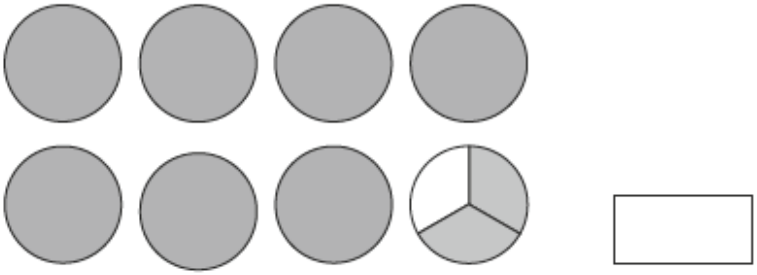

2 Fill in the blanks on the number line below.

(a)

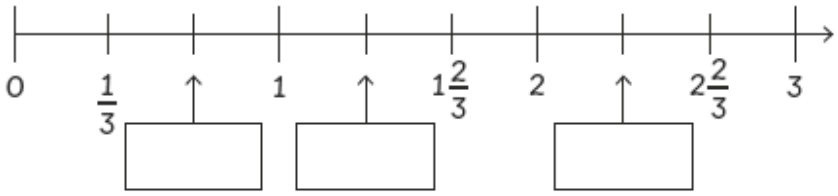

(b)

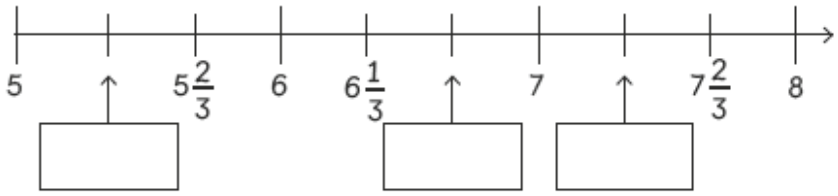

(c)

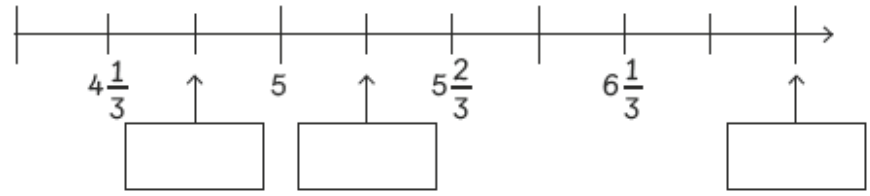

(d)

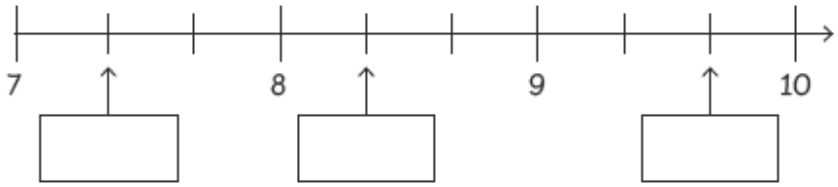