Drawing Soundwaves

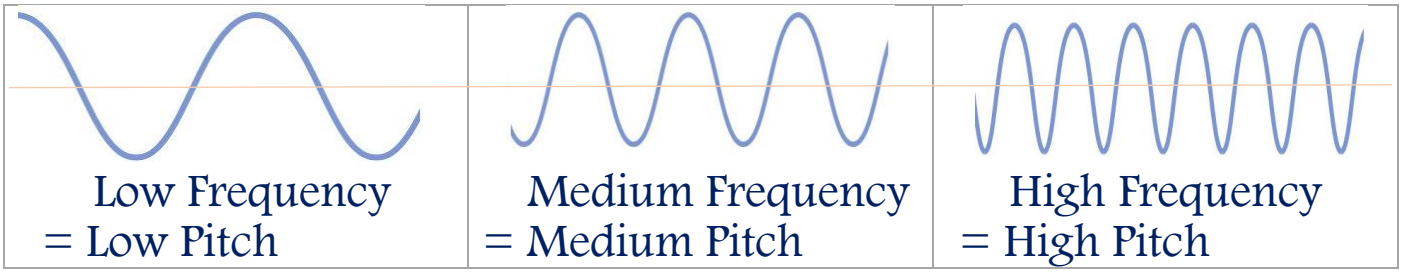

Frequency = **how often** the waves go by. This will determine the **pitch** of the sound.

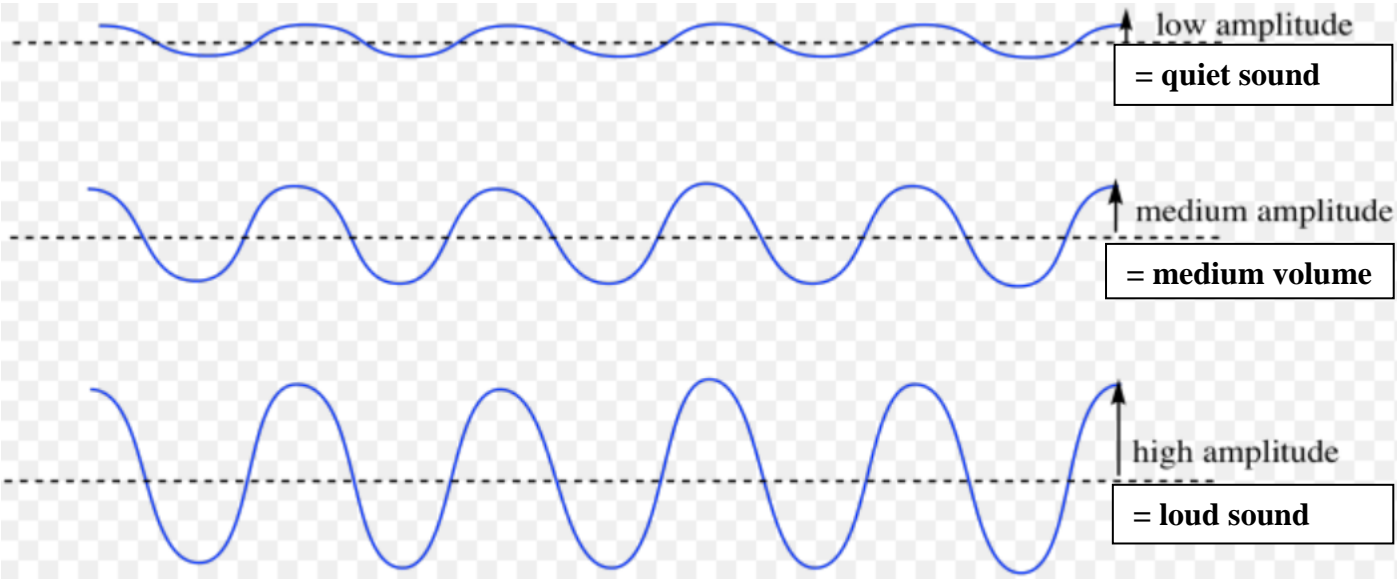

Amplitude = **size** of the sound wave. It shows how much **energy** the wave is carrying.

You can think of it as **wave height**. This will determine the **volume** of the sound.

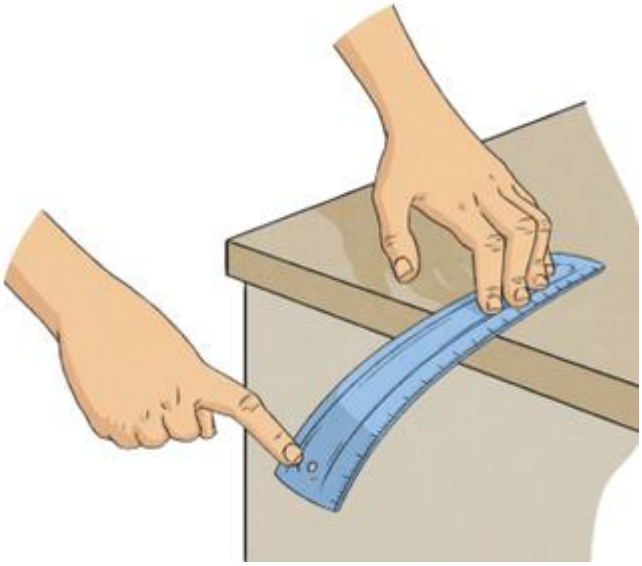

Experiment making a ruler vibrate over the edge of a desk.

Observe how the ruler moves and sounds when different lengths are allowed to vibrate.

When does it have a high frequency?
When does it have a low frequency ?

When does it have a high amplitude?
When does it have a low amplitude?

Draw the sound waves that you would hear. Think about the sound's frequency (pitch) and amplitude (volume).

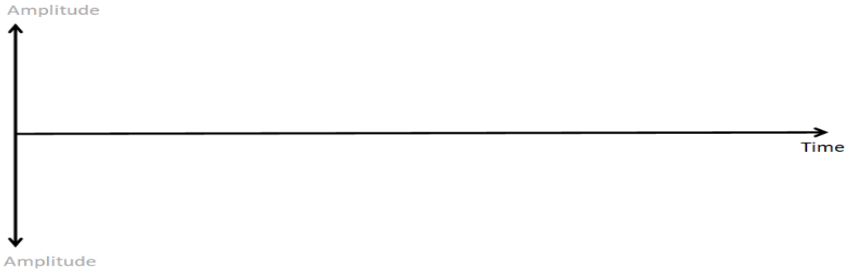	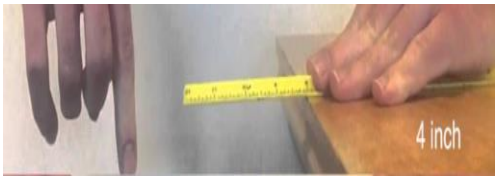
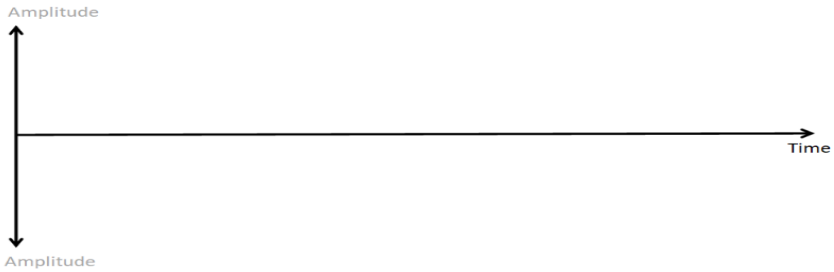	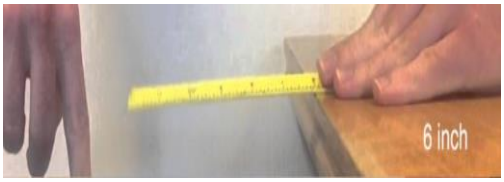
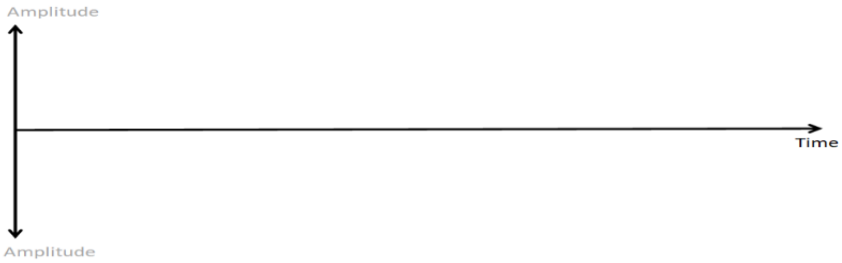	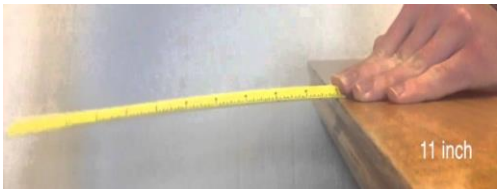

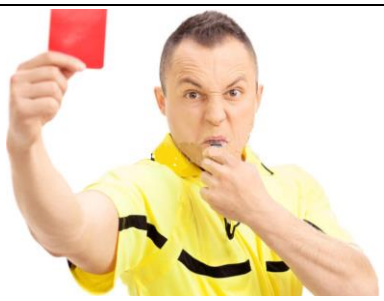 Referee's whistle	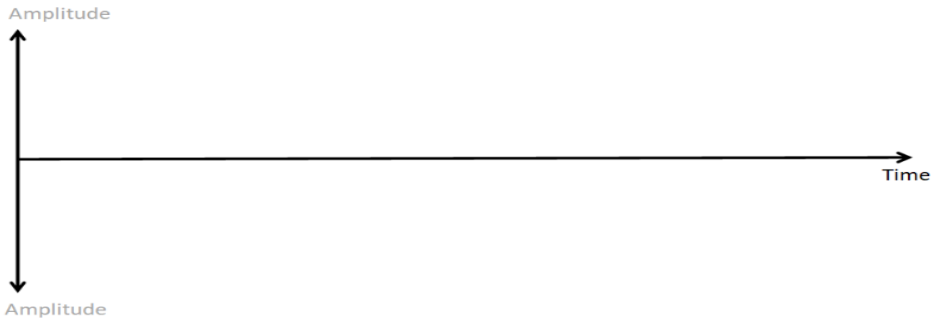
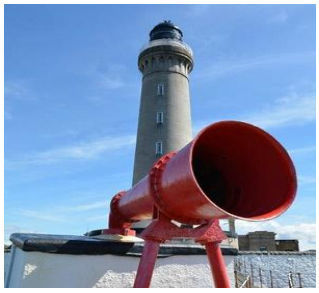 Fog Horn	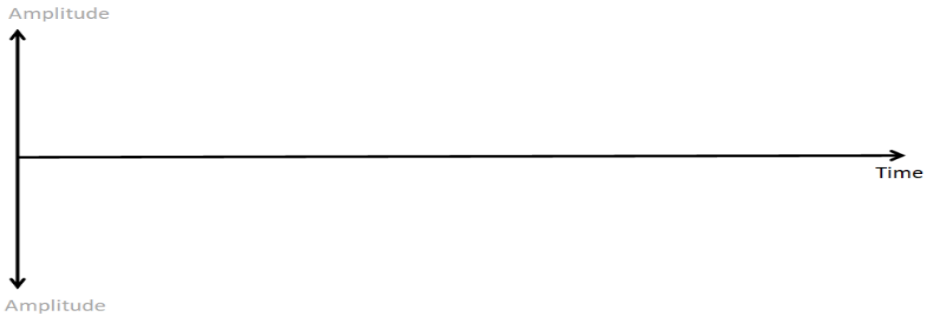
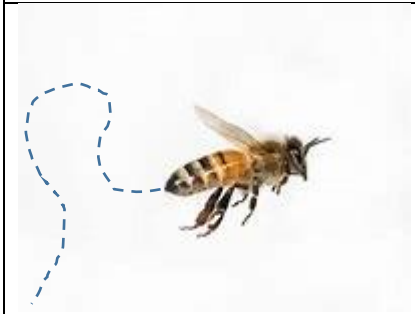 A bee flying around	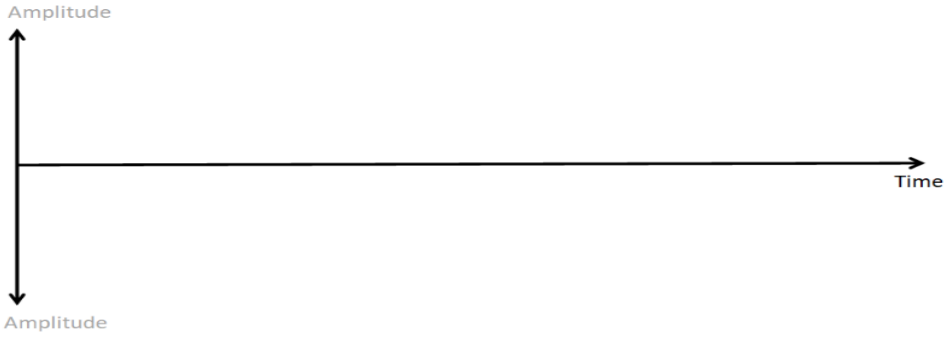