Instructions

You **may not** use a calculator to answer any questions in this test.

Questions and answers

You have **50 minutes** to complete this test.

Follow the instructions for each question.

Work as quickly and as carefully as you can.

If you need to do working out, you can use the space around the question.

Some questions have a method box like this:

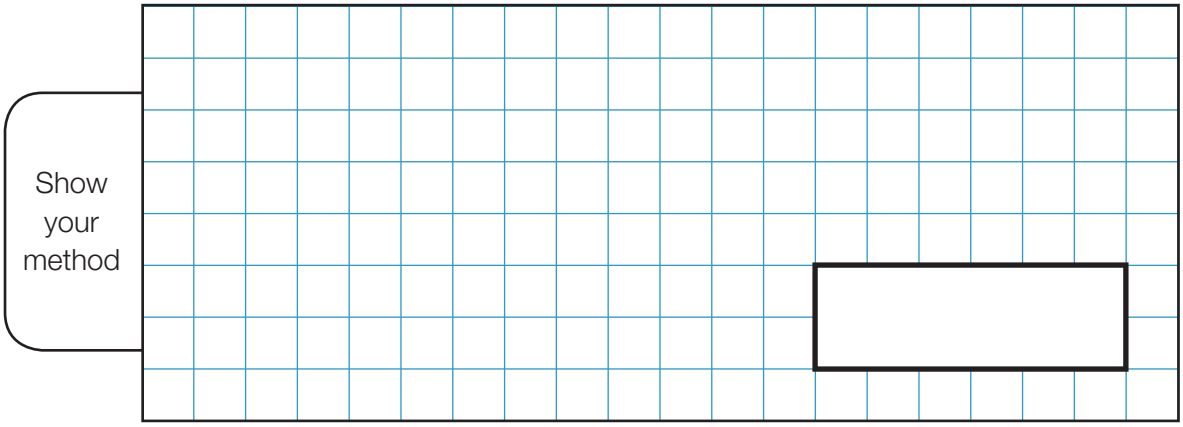

For these questions you may get a mark for showing your method.

If you cannot do one of the questions, **go on to the next one**.

You can come back to it later, if you have time.

If you finish before the end, **go back and check your work**.

Marks

The number under each line at the side of the page tells you the maximum number of marks for each question.

11 Fill in the decimals marked by each arrow.

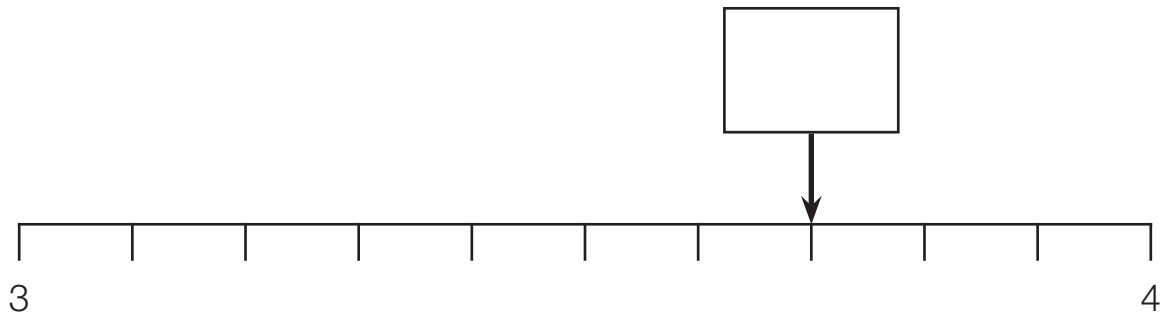

1 mark

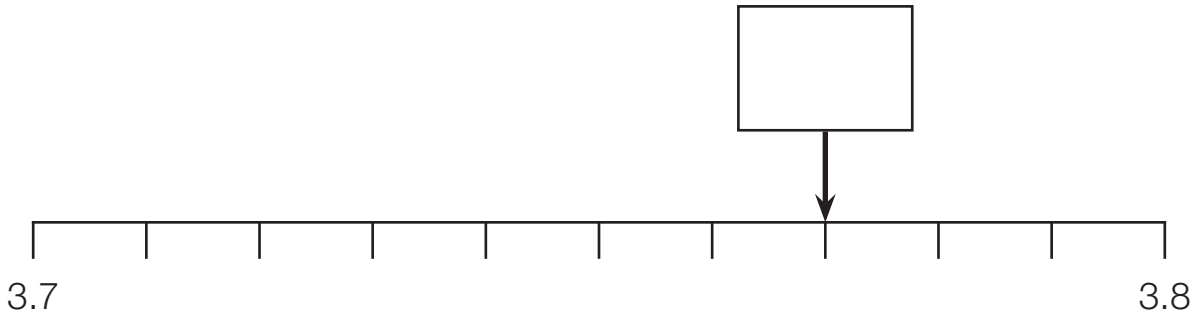

1 mark

12 Aisha runs 4 laps of a running track.

The total distance Aisha runs is 800 metres.

Ben runs 7 laps of the same track.

How far does Ben run?

Show your method

m

2 marks

13

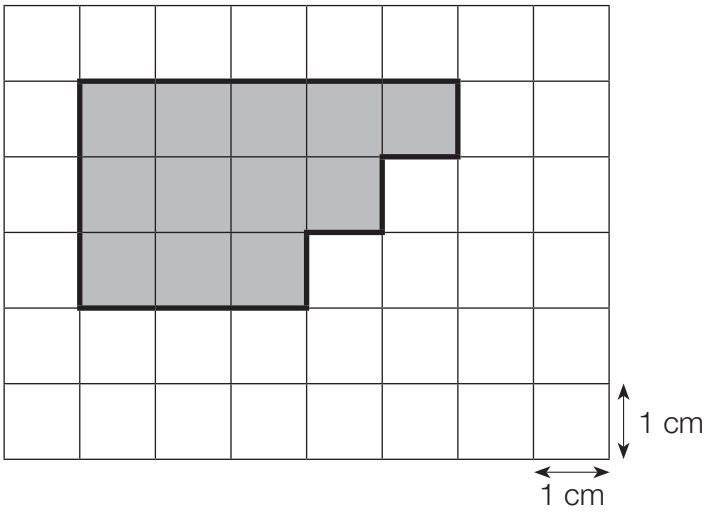

A shape is drawn on a centimetre square grid.

What is the area of the shape?

$\boxed{\qquad\qquad \text{cm}^2}$

1 mark

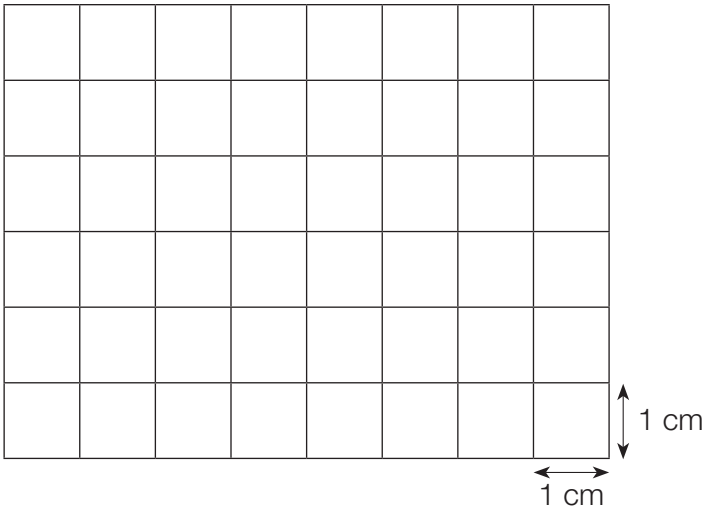

Draw a shape with an area that is **three quarters** the size of the one above.

1 mark

14

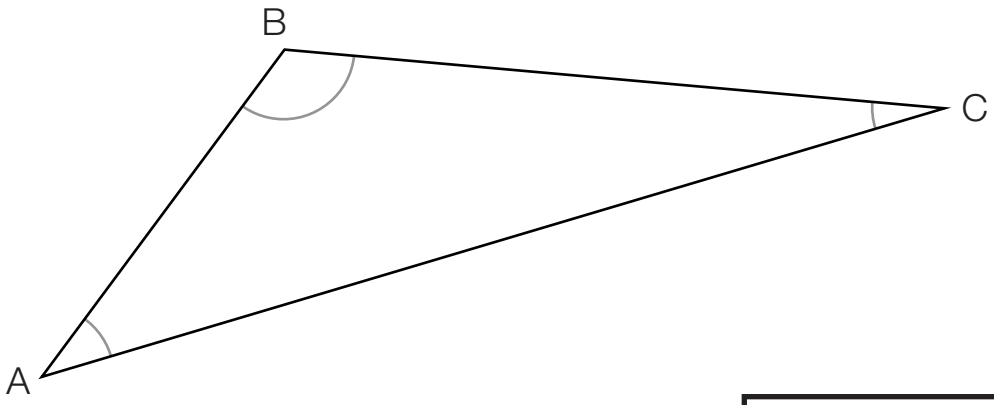

Measure the angle at B.

°

1 mark

15

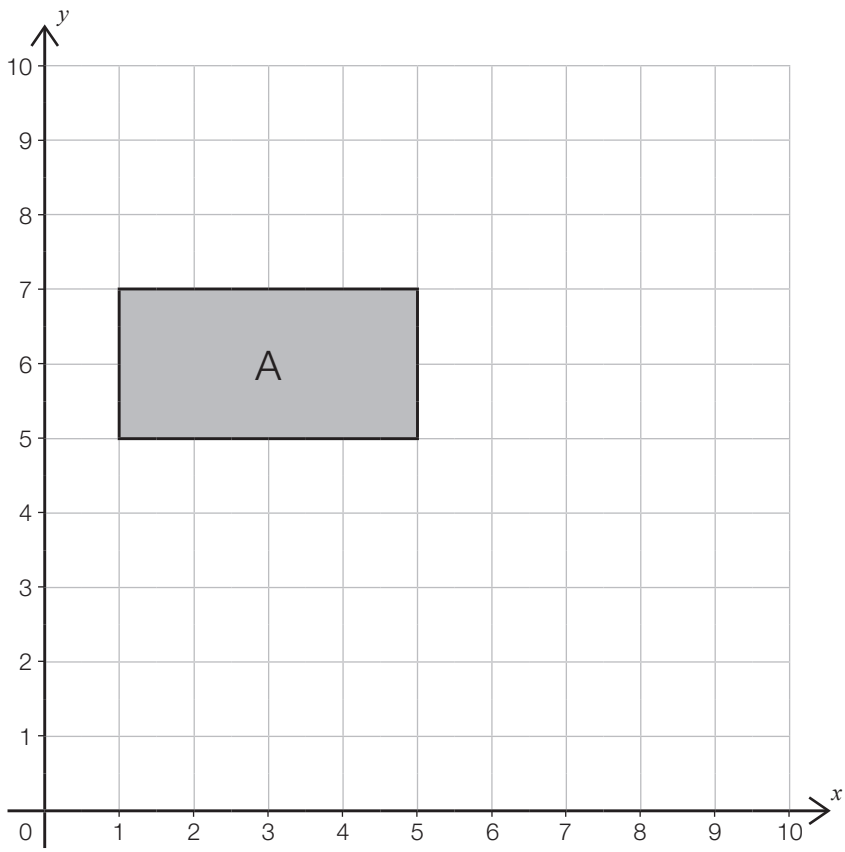

Rectangle A is translated 4 squares right and 3 squares down.

Draw the new rectangle.

1 mark

16 Max has made a 3D shape using centimetre cubes.

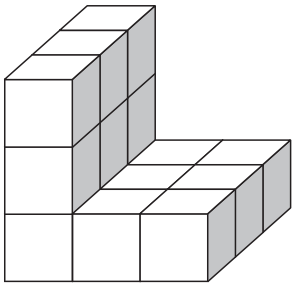

Max says,

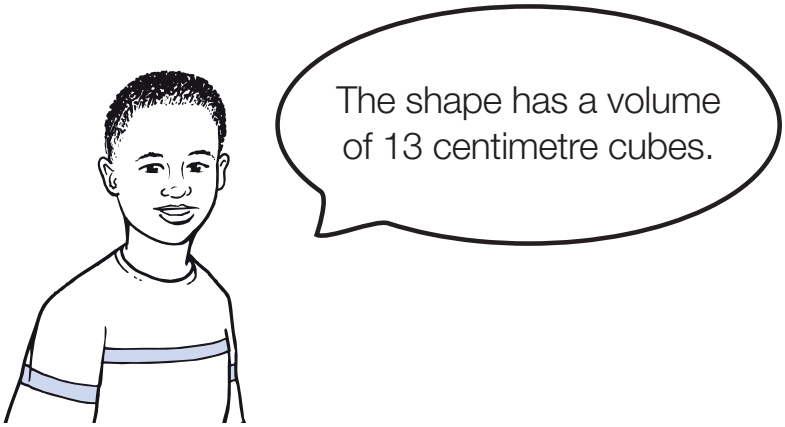

Is Max correct?

Explain your answer.

1 mark

17

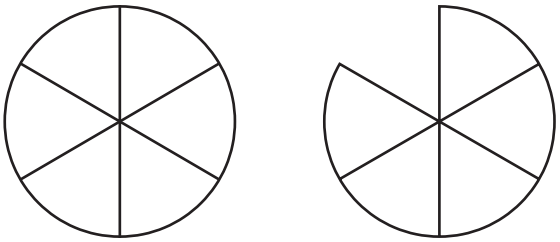

Write $1\frac{5}{6}$ as an improper fraction.

You can use the diagram to help you.

1 mark

Write $\frac{13}{5}$ as a mixed number.

1 mark

Use the **same** number to complete the boxes.

$$3\frac{4}{\square} = \frac{25}{\square}$$

1 mark

18

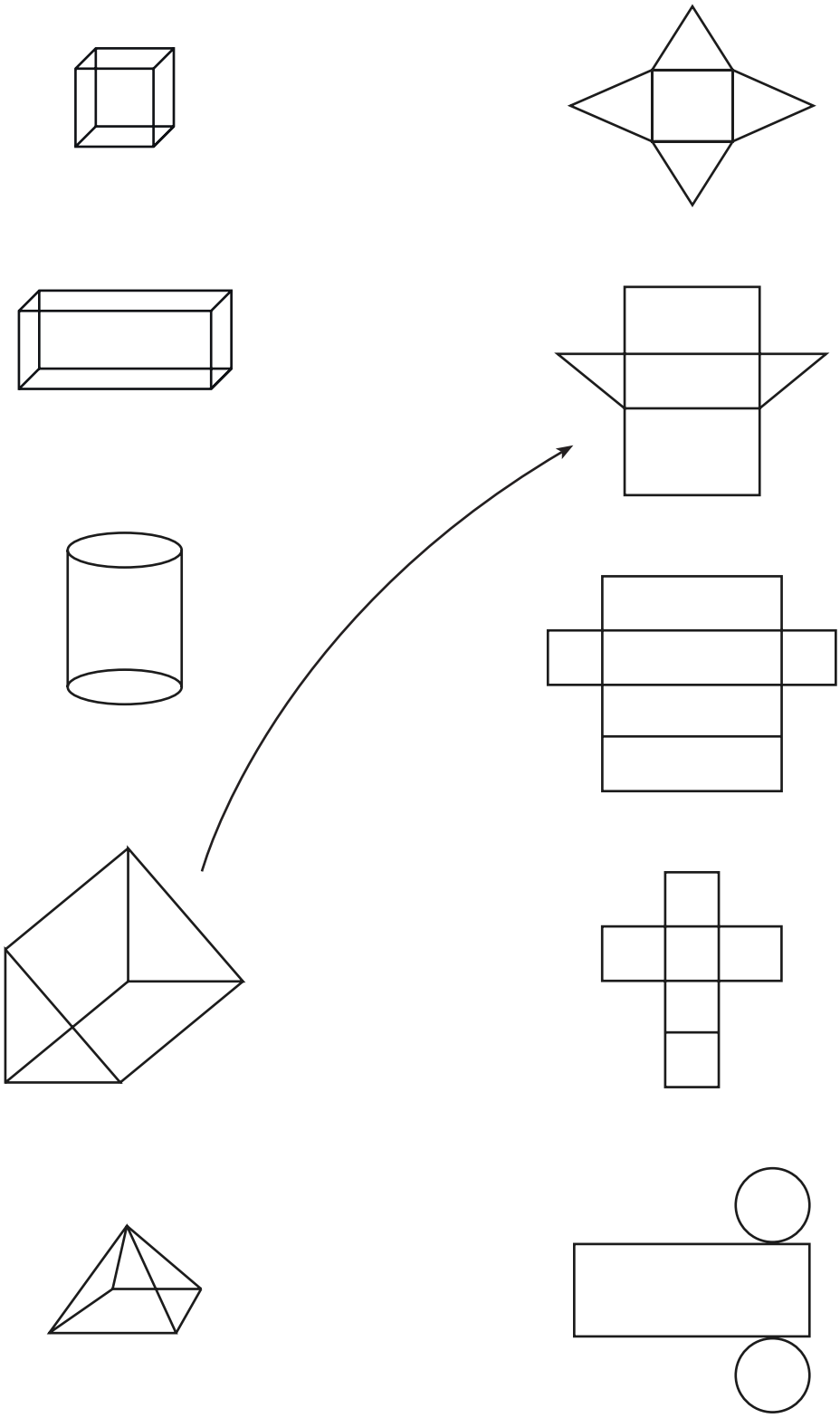

Match each net to the correct 3D solid.

One has been done for you.

2 marks

19

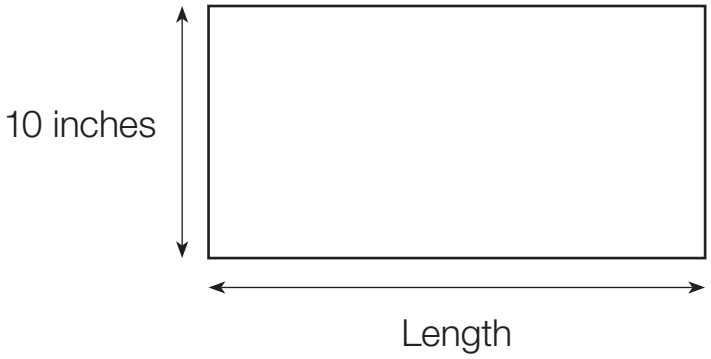

The length of a paving slab is **double** the width.

One inch is approximately 2.5 cm.

Work out the approximate length of the paving slab in centimetres.

Show your method

cm

2 marks

20

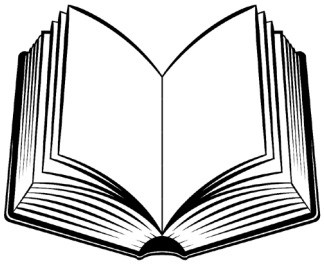

Kate's book has 280 pages.

She reads a quarter of the book on Monday.

She reads 50% of the remaining pages on Tuesday.

Calculate how many pages of the book Kate read on Tuesday.

Show your method

pages

2 marks

21

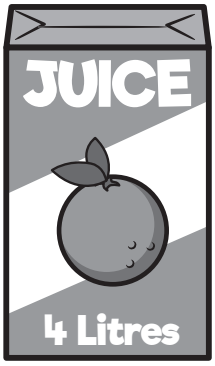

Eva buys 4 litres of juice.

She drinks 750 ml of the juice herself and shares the rest between her five friends.

How much juice does each friend get?

Show your method

ml

2 marks

END OF TEST