Here is a balance.

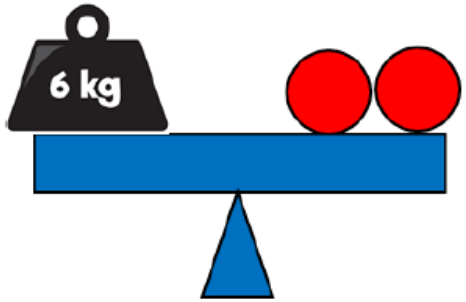

Here is another.

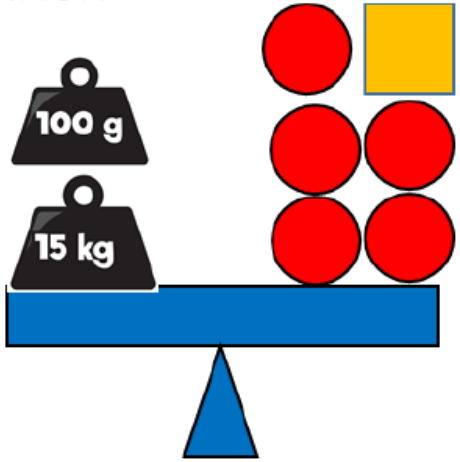

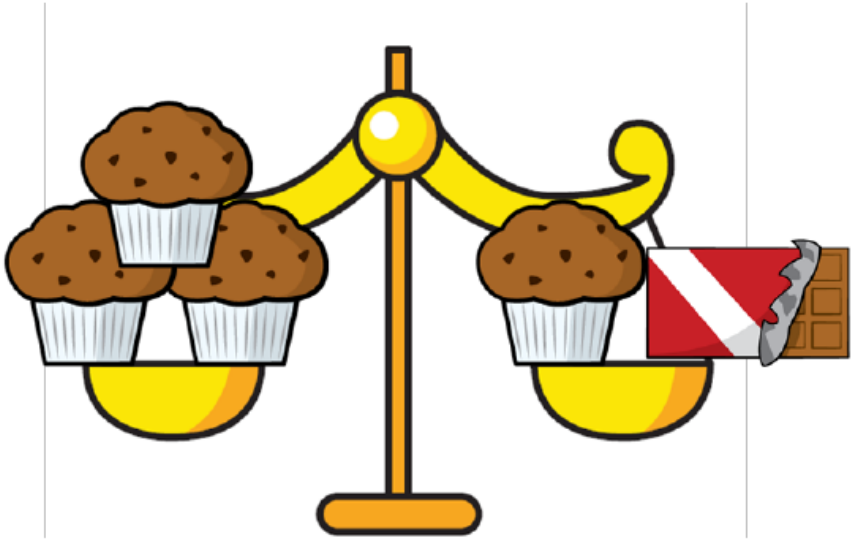

Work out the value of

The chocolate bar weighs 100 g.
How much does one muffin weigh?

How much does each side weigh?