CHAPTER 17 COMPOSITES

EXERCISE 64, Page 373

1. Calculate the stiffness matrix (Q) and derive the (A), (B) and (D) matrices for a sheet of aluminium 1 mm thick. The following material properties can be assumed:

$E = 70$ GPa and $\upsilon = 0.35$ and for an isotropic material: $G = \dfrac{E}{2(1+\upsilon)}$

$$(A) = (Q)h \qquad \text{and} \qquad (D) = (Q)\frac{h^3}{12}$$

$$G = \frac{E}{2(1+\upsilon)} = \frac{70}{2(1+0.35))} = 25.93 \text{ GPa}$$

$$1-\upsilon^2 = 1-0.35^2 = 0.8775$$

$$(\mathrm{Q}) = \left[\frac{1}{1-\nu^2}\right]\begin{pmatrix} \mathrm{E} & \nu\mathrm{E} & 0 \\ \nu\mathrm{E} & \mathrm{E} & 0 \\ 0 & 0 & (1-\nu^2)\mathrm{G} \end{pmatrix}$$

i.e. $$(\mathrm{Q}) = \frac{1}{0.8775}\begin{pmatrix} 70 & 0.35(70) & 0 \\ 0.35(70) & 70 & 0 \\ 0 & 0 & 0.885(25.93) \end{pmatrix} \text{ in GPa}$$

i.e. $$(\boldsymbol{Q}) = \begin{pmatrix} \mathbf{79.77} & \mathbf{27.92} & \mathbf{0} \\ \mathbf{27.92} & \mathbf{79.77} & \mathbf{0} \\ \mathbf{0} & \mathbf{0} & \mathbf{25.93} \end{pmatrix} \textbf{ in GPa}$$

$(A) = (Q)h$ where $h = 1.0$ mm

i.e. $(A) = (Q)(1.0)$

The units of (A) are: (GPa) mm $= (10^3 \text{ MPa})\text{mm} = (10^3 \text{ N/mm}^2)\text{mm}$

$$(\boldsymbol{A}) = \begin{pmatrix} \mathbf{79.77} & \mathbf{27.92} & \mathbf{0} \\ \mathbf{27.92} & \mathbf{79.77} & \mathbf{0} \\ \mathbf{0} & \mathbf{0} & \mathbf{25.93} \end{pmatrix} \textbf{ in kN/mm}$$

© Carl Ross, John Bird & Andrew Little Published by Taylor and Francis

$(B) = 0$ due to symmetry

$$(D) = (Q)\frac{h^3}{12} = (Q)\left(\frac{1}{12}\times 1.0^3\right) = \frac{1}{12}(Q)$$

The units of (*D*) are: $(\text{GPa})(\text{mm}^3) = \left(10^3\ \text{MPa}\right)(\text{mm}^3) = \left(10^3\ \text{N/mm}^2\right)(\text{mm}^3) = 10^3\ \text{N mm}$

$$(D) = \begin{pmatrix} \mathbf{6.648} & \mathbf{2.327} & \mathbf{0} \\ \mathbf{2.327} & \mathbf{6.648} & \mathbf{0} \\ \mathbf{0} & \mathbf{0} & \mathbf{2.161} \end{pmatrix} \textbf{ in kN mm}$$

2. Show that the inverse of (*A*) in Problem 1 is:

$$(\text{a}) = \begin{pmatrix} 1.429\times 10^{-5} & -5.0\times 10^{-6} & 0 \\ -5.0\times 10^{-6} & 1.429\times 10^{-5} & 0 \\ 0 & 0 & 3.857\times 10^{-5} \end{pmatrix} \text{ in mm/N}$$

From Problem 1,

$$(A) = \begin{pmatrix} 79.77 & 27.92 & 0 \\ 27.92 & 79.77 & 0 \\ 0 & 0 & 25.93 \end{pmatrix} \text{ in kN/mm}$$

hence,

$$\left[\text{A}^{\text{C}}\right] = \begin{pmatrix} +\begin{vmatrix} 79.77 & 0 \\ 0 & 25.93 \end{vmatrix} & -\begin{vmatrix} 27.92 & 0 \\ 0 & 25.93 \end{vmatrix} & +\begin{vmatrix} 27.92 & 79.77 \\ 0 & 0 \end{vmatrix} \\ -\begin{vmatrix} 27.92 & 0 \\ 0 & 25.93 \end{vmatrix} & +\begin{vmatrix} 79.77 & 0 \\ 0 & 25.93 \end{vmatrix} & -\begin{vmatrix} 79.77 & 27.92 \\ 0 & 0 \end{vmatrix} \\ +\begin{vmatrix} 27.92 & 0 \\ 79.77 & 0 \end{vmatrix} & -\begin{vmatrix} 79.77 & 0 \\ 27.92 & 0 \end{vmatrix} & +\begin{vmatrix} 79.77 & 27.92 \\ 27.92 & 79.77 \end{vmatrix} \end{pmatrix}$$

i.e.

$$\left(\text{A}^{\text{C}}\right) = \begin{pmatrix} 2068 & -724.0 & 0 \\ -724.0 & 2068 & 0 \\ 0 & 0 & 5584 \end{pmatrix}$$

© Carl Ross, John Bird & Andrew Little Published by Taylor and Francis

and $$\left(A^{CT}\right) = \begin{pmatrix} 2068 & -724.0 & 0 \\ -724.0 & 2068 & 0 \\ 0 & 0 & 5584 \end{pmatrix}$$

The determinate of A, $|A| = 79.77(2068) + 27.92(-724)$

$= \mathbf{144800}$

$$(a) = \frac{1}{144800}(A)^{a}$$

i.e. $$(a) = \begin{pmatrix} 0.00001428 & -0.000005 & 0 \\ -0.000005 & 0.00001428 & 0 \\ 0 & 0 & 0.00003856 \end{pmatrix} \text{ in mm/N}$$

or $$(\mathbf{a}) = \begin{pmatrix} 1.428\times10^{-5} & -5.0\times10^{-6} & 0 \\ -5.0\times10^{-6} & 1.428\times10^{-5} & 0 \\ 0 & 0 & 3.856\times10^{-5} \end{pmatrix} \textbf{ in mm/N}$$

3. An aluminium sheet is 1 mm thick 300 mm long and 200 mm wide. The sheet is clamped at one end, and a tensile load of 6 kN is applied across the 200 mm width (i.e. the x direction). Using the stiffness matrix (Q) (for question 1 above), determine the strains and hence the stress in the *x* and *y* directions, given the matrix (a). For the aluminium assume that $E = 70$ GPa, $\upsilon = 0.35$, and for an isotropic material: $G = \dfrac{E}{2(1+\upsilon)}$

Also given: $$(a) = \begin{pmatrix} 1.429\times10^{-5} & -5.0\times10^{-6} & 0 \\ -5.0\times10^{-6} & 1.429\times10^{-5} & 0 \\ 0 & 0 & 3.857\times10^{-5} \end{pmatrix} \text{ in mm/N}$$

$$\begin{pmatrix} N \\ M \end{pmatrix} = \begin{pmatrix} A & B \\ B & D \end{pmatrix}\begin{pmatrix} \varepsilon^{o} \\ \kappa \end{pmatrix} \quad \text{and} \quad \begin{pmatrix} \varepsilon^{o} \\ \kappa \end{pmatrix} = \begin{pmatrix} A & B \\ B & D \end{pmatrix}^{-1}\begin{pmatrix} N \\ M \end{pmatrix}$$

and $(B) = 0$ due to symmetry

Hence, $(N) = (A)\left(\varepsilon^{o}\right) + (B)(\kappa)$

Therefore, $\left(\varepsilon^{o}\right) = (a)(N)$

© Carl Ross, John Bird & Andrew Little Published by Taylor and Francis

Now, $N_X = 6000/200 = 30$ N/mm

Hence, $$(N) = \begin{pmatrix} 30 \\ 0 \\ 0 \end{pmatrix} \text{ in N/mm}$$

$$(\varepsilon^o) = (a)\begin{pmatrix} 30 \\ 0 \\ 0 \end{pmatrix} \quad \text{units: (mm/N)(N/mm)}$$

$$(\varepsilon^0) = \begin{pmatrix} 0.00001428 & -0.000005 & 0 \\ -0.000005 & 0.00001428 & 0 \\ 0 & 0 & 0.00003856 \end{pmatrix}\begin{pmatrix} 30 \\ 0 \\ 0 \end{pmatrix}$$

$$(\boldsymbol{\varepsilon^o}) = \begin{pmatrix} \mathbf{4.287\times10^{-4}} \\ \mathbf{-1.5\times10^{-4}} \\ \mathbf{0} \end{pmatrix} \textbf{ in units of strain}$$

$$(\sigma) = (Q)(\varepsilon^o)$$

where (Q) is given by:

$$(Q) = \left[\frac{1}{1-\nu^2}\right]\begin{pmatrix} E & \nu E & 0 \\ \nu E & E & 0 \\ 0 & 0 & (1-\nu^2)G \end{pmatrix}$$

i.e. $$(Q) = \begin{pmatrix} 79.77 & 27.92 & 0 \\ 27.92 & 79.77 & 0 \\ 0 & 0 & 25.93 \end{pmatrix} \text{ in GPa}$$

and

$$\begin{pmatrix} \sigma_x \\ \sigma_y \\ \tau_{xy} \end{pmatrix} = \begin{pmatrix} 79.77 & 27.92 & 0 \\ 27.92 & 79.77 & 0 \\ 0 & 0 & 25.93 \end{pmatrix}\begin{pmatrix} 4.287\times10^{-4} \\ -1.5\times10^{-4} \\ 0 \end{pmatrix}$$

$$\begin{pmatrix} \boldsymbol{\sigma_x} \\ \boldsymbol{\sigma_y} \\ \boldsymbol{\tau_{xy}} \end{pmatrix} = \begin{pmatrix} \mathbf{30} \\ \mathbf{0} \\ \mathbf{0} \end{pmatrix} \textbf{ MPa}$$

© Carl Ross, John Bird & Andrew Little Published by Taylor and Francis

4. The aluminium sheet described in Problem 1 above is 1 mm thick, 300 mm long and 200 mm wide. The sheet is clamped at one end forming a 300 mm long cantilever. A load is applied which produces a pure bending moment of 2000 N mm across the 200 mm width of the sheet (i.e. M_x). Using the stiffness matrix (Q) (for Problem 1 above), determine the strain on the top and bottom of the sheet. Use this to determine the stress on the top and bottom of the sheet and sketch the graph of stresses in the x and y directions, given the matrix (d).

$$(\mathrm{d}) = \begin{pmatrix} 0.0001714 & -0.00006 & 0 \\ -0.00006 & 0.0001714 & 0 \\ 0 & 0 & 0.0004628 \end{pmatrix} \text{ in units } \mathrm{N^{-1}mm^{-1}}$$

$$\left[(\kappa) = \begin{pmatrix} 0.001714 \\ -0.00006 \\ 0 \end{pmatrix} \text{in units of mm}^{-1},\ (\sigma)_{\mathrm{TOP}} = \begin{pmatrix} -60.0 \\ 0 \\ 0 \end{pmatrix} \text{in MPa},\ (\sigma)_{\mathrm{BOT}} = \begin{pmatrix} 60.0 \\ 0 \\ 0 \end{pmatrix} \text{in MPa} \right]$$

$$\begin{pmatrix} N \\ M \end{pmatrix} = \begin{pmatrix} A & B \\ B & D \end{pmatrix} \begin{pmatrix} \varepsilon^o \\ \kappa \end{pmatrix} \quad \text{and} \quad \begin{pmatrix} \varepsilon^o \\ \kappa \end{pmatrix} = \begin{pmatrix} A & B \\ B & D \end{pmatrix}^{-1} \begin{pmatrix} N \\ M \end{pmatrix} = \begin{pmatrix} a & b \\ h & d \end{pmatrix} \begin{pmatrix} N \\ M \end{pmatrix}$$

Hence, $(\mathrm{M}) = (\mathrm{B})(\varepsilon^o) + (\mathrm{D})(\kappa)$

and $(B) = 0$ due to symmetry

and $(\mathrm{h}) = 0$

$$\Rightarrow \ [\kappa] = [\mathrm{h}]\ [\mathrm{N}] + \underbrace{[\mathrm{d}]\ [\mathrm{M}]}_{=0}$$

Loading of 2000 N mm over 200 mm width

M_x = 2000/200 = 10 N mm/mm (i.e. Newtons)

$$[\mathrm{d}] = \begin{pmatrix} 0.0001714 & -0.00006 & 0 \\ -0.00006 & 0.0001714 & 0 \\ 0 & 0 & 0.0004628 \end{pmatrix} \ \mathrm{N^{-1}mm^{-1}}$$

$$(\kappa) = (\mathrm{h})(\mathrm{N})$$

© Carl Ross, John Bird & Andrew Little Published by Taylor and Francis

$$(\kappa) = \begin{pmatrix} 0.0001714 & -0.00006 & 0 \\ -0.00006 & 0.0001714 & 0 \\ 0 & 0 & 0.0004628 \end{pmatrix} \begin{pmatrix} 10 \\ 0 \\ 0 \end{pmatrix}$$

i.e.

$$(\kappa) = \begin{pmatrix} \mathbf{0.001714} \\ \mathbf{-0.00006} \\ 0 \end{pmatrix} \mathbf{mm^{-1}}$$

$$(\varepsilon(z)) = (\varepsilon^0) + \cancel{(z)(\kappa)} \rightarrow = 0$$

Top surface $\Rightarrow$ $z = -0.5$ mm (z is +ve downwards)

$$(\varepsilon) = -0.5(\kappa)$$

$$(\varepsilon) = \begin{pmatrix} -0.000857 \\ 0.0003 \\ 0 \end{pmatrix} \text{ strain}$$

$$(\sigma) = (Q)(\varepsilon^o)$$

$$(\sigma) = \begin{pmatrix} 79.77 & 27.92 & 0 \\ 27.92 & 79.77 & 0 \\ 0 & 0 & 25.93 \end{pmatrix} \begin{pmatrix} -0.000857 \\ 0.0003 \\ 0 \end{pmatrix} \text{ N/mm}^2 \times 10^3$$

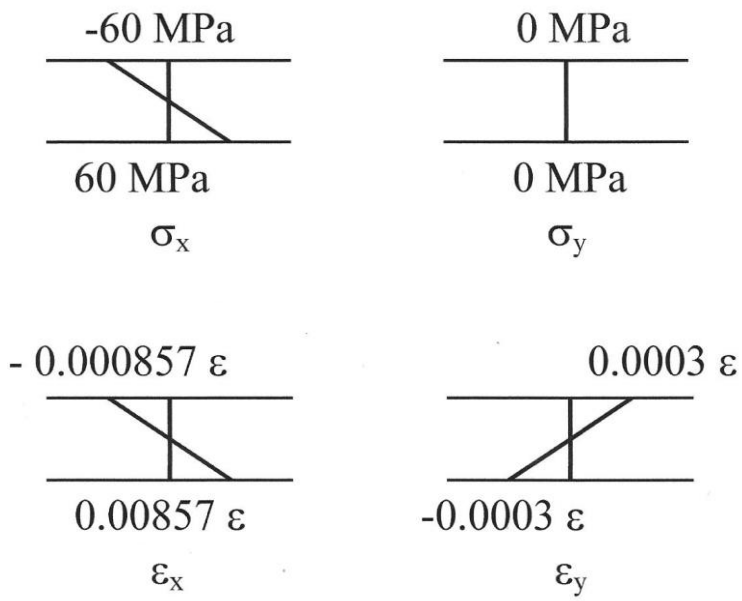

$$(\sigma)_{\mathbf{TOP}} = \begin{pmatrix} \mathbf{-68.36 + 8.376} \\ \mathbf{-23.93 - 23.93} \\ \mathbf{0} \end{pmatrix} \times \mathbf{10^3} = \begin{pmatrix} \mathbf{-60} \\ 0 \\ 0 \end{pmatrix} \mathbf{MPa}$$

Mid-plane: $z = 0 \Rightarrow (k) = 0$ so $(\sigma)_{MIDPLANE} = 0$

Bottom surface $\Rightarrow$ $z = +0.5$ mm

$$(\sigma) = \begin{pmatrix} 79.77 & 27.92 & 0 \\ 27.92 & 79.77 & 0 \\ 0 & 0 & 25.93 \end{pmatrix} \begin{pmatrix} 0.000857 \\ -0.0003 \\ 0 \end{pmatrix}$$

© Carl Ross, John Bird & Andrew Little Published by Taylor and Francis

$$(\sigma)_{\text{BOTTOM}} = \begin{pmatrix} 68.36 - 8.376 \\ 23.93 + 23.93 \\ 0 \end{pmatrix} \times 10^3 = \begin{pmatrix} 60 \\ 0 \\ 0 \end{pmatrix} \text{MPa}$$

© Carl Ross, John Bird & Andrew Little Published by Taylor and Francis

EXERCISE 65, Page 381

1.

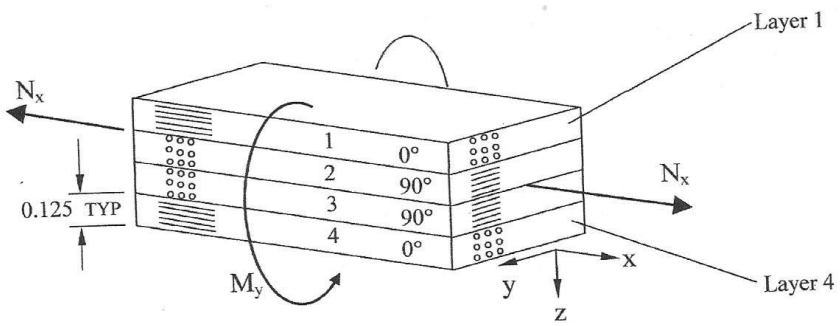

A laminate, shown below, consists of 4 plies of unidirectional high modulus carbon fibres in an epoxy resin, each 0.125 mm thick and arranged as $(0/90)_s$. Given that $E_1 = 180$ GPa, $E_2 = 8$ GPa, $G_{12} = 5$ GPa and $\upsilon_{12} = 0.3$, calculate the reduced stiffness matrices (Q) for the single plies along the fibres (i.e. at 0°).

$E_1 = 180$ GPa, $E_2 = 8$ GPa, $G_{12} = 5$ GPa, $\upsilon_{12} = 0.3$, $v_{21} = \dfrac{E_2}{E_1} v_{12}$

and $$v_{21} = \frac{8}{180}(0.3) = 0.01333$$

$$(Q)_0 = (Q)_{90}$$

$$= \left[\frac{1}{1-\upsilon_{12}\upsilon_{21}}\right]\begin{pmatrix} E_1 & \upsilon_{21}E_1 & 0 \\ \upsilon_{12}E_2 & E_2 & 0 \\ 0 & 0 & (1-\upsilon_{12}\upsilon_{21})G_{12} \end{pmatrix}$$

$$= \left[\frac{1}{0.996}\right]\begin{pmatrix} 180 & 0.01333(180 & 0 \\ 0.3(8) & 8 & 0 \\ 0 & 0 & 0.995(5) \end{pmatrix}$$

i.e. $$(\mathbf{Q_0}) = (\mathbf{Q_{90}}) = \begin{pmatrix} \mathbf{180.7} & \mathbf{2.41} & \mathbf{0} \\ \mathbf{2.41} & \mathbf{8.032} & \mathbf{0} \\ \mathbf{0} & \mathbf{0} & \mathbf{5} \end{pmatrix} \textbf{ in GPa}$$

2. For the laminate described in Problem 5, write out the transformation matrices (T) and $(T)^{-1}$

© Carl Ross, John Bird & Andrew Little Published by Taylor and Francis

$$(\mathbf{T})_0 = \begin{pmatrix} c^2 & s^2 & +2sc \\ s^2 & c^2 & -2sc \\ -sc & +sc & c^2 - s^2 \end{pmatrix} = \begin{pmatrix} \mathbf{1} & \mathbf{0} & \mathbf{0} \\ \mathbf{0} & \mathbf{1} & \mathbf{0} \\ \mathbf{0} & \mathbf{0} & \mathbf{1} \end{pmatrix}$$

$$[\mathbf{T}]_0^{-1} = \begin{pmatrix} c^2 & s^2 & -2sc \\ s^2 & c^2 & +2sc \\ +sc & -sc & c^2 - s^2 \end{pmatrix} = \begin{pmatrix} \mathbf{1} & \mathbf{0} & \mathbf{0} \\ \mathbf{0} & \mathbf{1} & \mathbf{0} \\ \mathbf{0} & \mathbf{0} & \mathbf{1} \end{pmatrix}$$

$$(\mathbf{T})_{90} = \begin{pmatrix} c^2 & s^2 & +2sc \\ s^2 & c^2 & -2sc \\ -sc & +sc & c^2 - s^2 \end{pmatrix} = \begin{pmatrix} \mathbf{0} & \mathbf{1} & \mathbf{0} \\ \mathbf{1} & \mathbf{0} & \mathbf{0} \\ \mathbf{0} & \mathbf{0} & \mathbf{-1} \end{pmatrix}$$

$$[\mathbf{T}]_{90}^{-1} = \begin{pmatrix} c^2 & s^2 & -2sc \\ s^2 & c^2 & +2sc \\ +sc & -sc & c^2 - s^2 \end{pmatrix} = \begin{pmatrix} \mathbf{0} & \mathbf{1} & \mathbf{0} \\ \mathbf{1} & \mathbf{0} & \mathbf{0} \\ \mathbf{0} & \mathbf{0} & \mathbf{-1} \end{pmatrix}$$

3. For the laminate described in Problem 5, calculate the reduced stiffness matrices $(Q^*)_0$ and $(Q^*)_{90}$ for the single plies with respect to the global x-axis (i.e. $\theta = 0°$).

In this case:

$(T)_0 =$ (I) the identity matrix (see Question 6)

$(T)_{90} = (T)_{90}^{-1}$ from inspection of (T) and $(T)^{-1}$

$$(Q^*)_{90} = (T)^{-1}(Q)(R)(T)(R)^{-1}$$

$$(Q^*)_0 = (Q)_0$$

Since $\theta = 0$ and $(T)_0 = \begin{pmatrix} 1 & 0 & 0 \\ 0 & 1 & 0 \\ 0 & 0 & 1 \end{pmatrix}$

$$(Q)_{90} = \begin{pmatrix} 180.7 & 2.41 & 0 \\ 2.41 & 8.032 & 0 \\ 0 & 0 & 5.0 \end{pmatrix} \text{in GPa}$$

© Carl Ross, John Bird & Andrew Little Published by Taylor and Francis

$$(T)(R)^{-1} = \begin{pmatrix} 0 & 1 & 0 \\ 1 & 0 & 0 \\ 0 & 0 & -1 \end{pmatrix} \begin{pmatrix} 1 & 0 & 0 \\ 0 & 1 & 0 \\ 0 & 0 & 0.5 \end{pmatrix} = \begin{bmatrix} 0 & 1 & 0 \\ 1 & 0 & 0 \\ 0 & 0 & -0.5 \end{bmatrix}$$

$$(R)(T)(R)^{-1} = \begin{pmatrix} 1 & 0 & 0 \\ 0 & 1 & 0 \\ 0 & 0 & 2 \end{pmatrix} \begin{pmatrix} 0 & 1 & 0 \\ 1 & 0 & 0 \\ 0 & 0 & -0.5 \end{pmatrix} = \begin{pmatrix} 0 & 1 & 0 \\ 1 & 0 & 0 \\ 0 & 0 & -1 \end{pmatrix}$$

$$(Q)(R)(T)(R)^{-1} = \begin{pmatrix} 180.7 & 2.41 & 0 \\ 2.41 & 8.032 & 0 \\ 0 & 0 & 5 \end{pmatrix} \begin{pmatrix} 0 & 1 & 0 \\ 1 & 0 & 0 \\ 0 & 0 & -1 \end{pmatrix} = \begin{pmatrix} 2.41 & 180.7 & 0 \\ 8.032 & 2.41 & 0 \\ 0 & 0 & -5 \end{pmatrix}$$

$$(Q^*)_{90} = (T)^{-1}(Q)(R)(T)(R)^{-1}$$

$$(Q^*)_{90} = \begin{pmatrix} 0 & 1 & 0 \\ 1 & 0 & 0 \\ 0 & 0 & -1 \end{pmatrix} \begin{pmatrix} 2.41 & 180.7 & 0 \\ 8.032 & 2.41 & 0 \\ 0 & 0 & -5 \end{pmatrix}$$

i.e. $$(Q^*)_{90} = \begin{pmatrix} \mathbf{8.032} & \mathbf{2.41} & \mathbf{0} \\ \mathbf{2.41} & \mathbf{180.7} & \mathbf{0} \\ \mathbf{0} & \mathbf{0} & \mathbf{5} \end{pmatrix} \text{ in GPa}$$

4. A load of 1 N/mm is applied in the *x*-direction (N_x) and a moment of 1 N mm/mm in the *y*-direction (M_y), to the laminate described in Problem 1, Exercise 65. Using the ABD and the abhd matrices for the laminate described in Problem 1 given below:

(i) Calculate the direct and the bending strains in the 0° and the 90° layers of the laminate.

(ii) Sketch the graph of the direct and the bending strains in the x and y directions through each layer of the laminate.

(iii) Calculate the direct and the bending stresses in the 0° and the 90° layers of the laminate.

(iv) Sketch the graph of the direct and the bending stresses in the x and y directions through each layer of the laminate.

© Carl Ross, John Bird & Andrew Little Published by Taylor and Francis

$$(\mathrm{ABD}) = \begin{pmatrix} 47.19 & 1.205 & 0 & 0 & 0 & 0 \\ 1.205 & 47.19 & 0 & 0 & 0 & 0 \\ 0 & 0 & 2.50 & 0 & 0 & 0 \\ 0 & 0 & 0 & 1.658 & 0.0251 & 0 \\ 0 & 0 & 0 & 0.0251 & 0.3085 & 0 \\ 0 & 0 & 0 & 0 & 0 & 0.05208 \end{pmatrix} \times 10^{3} \qquad \begin{matrix} \mathrm{A\ in\ N/mm} \\ \mathrm{B\ in\ N} \\ \mathrm{D\ in\ N\,mm} \end{matrix}$$

$$(\mathrm{abd}) = \begin{pmatrix} 21.21 & -0.5414 & 0 & 0 & 0 & 0 \\ -0.5414 & 21.21 & 0 & 0 & 0 & 0 \\ 0 & 0 & 400 & 0 & 0 & 0 \\ 0 & 0 & 0 & 604 & -49.14 & 0 \\ 0 & 0 & 0 & -49.14 & 32.45 & 0 \\ 0 & 0 & 0 & 0 & 0 & 19200 \end{pmatrix} \times 10^{-6} \qquad \begin{matrix} \mathrm{a\ in\ mm/N} \\ \mathrm{b\ in\ 1/N} \\ \mathrm{d\ in\ 1/(N\,mm)} \end{matrix}$$

(i)

$$\begin{pmatrix} N \\ M \end{pmatrix} = \begin{pmatrix} A & B \\ B & D \end{pmatrix} \begin{pmatrix} \varepsilon^{o} \\ \kappa \end{pmatrix} \quad \text{and} \quad \begin{pmatrix} \varepsilon^{o} \\ \kappa \end{pmatrix} = \begin{pmatrix} A & B \\ B & D \end{pmatrix}^{-1} \begin{pmatrix} N \\ M \end{pmatrix}$$

and $\qquad (B) = 0$ due to symmetry

Hence, $\qquad (\mathrm{N}) = (\mathrm{A})(\varepsilon^{o}) + (\mathrm{B})(\kappa)$

Now, $N_x = 1$ N/mm and $M_y = 1$ N mm/mm

Therefore, $(\mathrm{N}) = \begin{pmatrix} 1 \\ 0 \\ 0 \end{pmatrix}$ in N/mm and $(\mathrm{M}) = \begin{pmatrix} 0 \\ 1 \\ 0 \end{pmatrix}$ in N

The direct and bending strains in the 0° and the 90° layers must be compatible.

$$(\varepsilon(\mathrm{z})) = (\varepsilon^{o}) + (\mathrm{z})(\kappa)$$

Mid-plane (direct) strain:

$$(\varepsilon^{0})_{0} = (\varepsilon^{0})_{90}$$

$$(\varepsilon^{0}) = (\mathrm{a})(\mathrm{N}) + (\mathrm{b})(\mathrm{M}) \qquad \text{where } (\mathrm{b}) = 0$$

Therefore,

© Carl Ross, John Bird & Andrew Little Published by Taylor and Francis

$$\left(\varepsilon^0\right) = (a)\begin{pmatrix}1\\0\\0\end{pmatrix} \text{ in } (\text{mm}/\text{N})(\text{N}/\text{mm}) \text{ i.e. strain}$$

$$\left(\varepsilon^0\right) = \begin{pmatrix}21.21 & -0.5414 & 0\\ -0.5414 & 21.21 & 0\\ 0 & 0 & 400\end{pmatrix}\begin{pmatrix}1\\0\\0\end{pmatrix} \times 10^{-6} \text{ strain}$$

i.e. $$\left(\boldsymbol{\varepsilon^0}\right) = \begin{pmatrix}\mathbf{21.21}\\ \mathbf{-0.5414}\\ \mathbf{0}\end{pmatrix} \textbf{ in units of } \boldsymbol{\mu\varepsilon}$$

Bending strain:

$$\left(\varepsilon^0\right)_{\text{BENDING}} = z(\kappa)$$

and $$(\kappa) = (h)(N) + (d)(M) \quad \text{where } (h) = 0$$

Therefore,

$$(k) = 0 + \begin{pmatrix}604 & -49.14 & 0\\ -49.14 & 3245 & 0\\ 0 & 0 & 19200\end{pmatrix}\begin{pmatrix}0\\1\\0\end{pmatrix} \times 10^{-6}$$

i.e. $$(\kappa) = \begin{pmatrix}-49.14\\ 3245\\ 0\end{pmatrix} \times 10^{-6} \frac{1}{\text{N mm}}(\text{N}) \text{ i.e. mm}^{-1}$$

$$(\varepsilon)_{\text{BENDING}} = z\begin{bmatrix}-49.14\\ 3245\\ 0\end{bmatrix} \text{ x } 10^{-6} \text{ mm/mm i.e. strain}$$

<u>Layer 1</u>

Top: $z = -0.25$ mm

$$(\boldsymbol{\varepsilon})_{\textbf{BENDING}} = (\mathbf{-0.25})\begin{pmatrix}\mathbf{-49.14}\\ \mathbf{3245}\\ \mathbf{0}\end{pmatrix} = \begin{pmatrix}\mathbf{+12.48}\\ \mathbf{-811.3}\\ \mathbf{0}\end{pmatrix} \boldsymbol{\mu\varepsilon}$$

<u>Layer 4</u>

Bottom: $z = 0.25$ mm

© Carl Ross, John Bird & Andrew Little Published by Taylor and Francis

$$(\varepsilon)_{\text{BENDING}} = (+0.25)\begin{pmatrix} -49.14 \\ 3245 \\ 0 \end{pmatrix} = \begin{pmatrix} -12.48 \\ +811.3 \\ 0 \end{pmatrix} \mu\varepsilon$$

(ii)

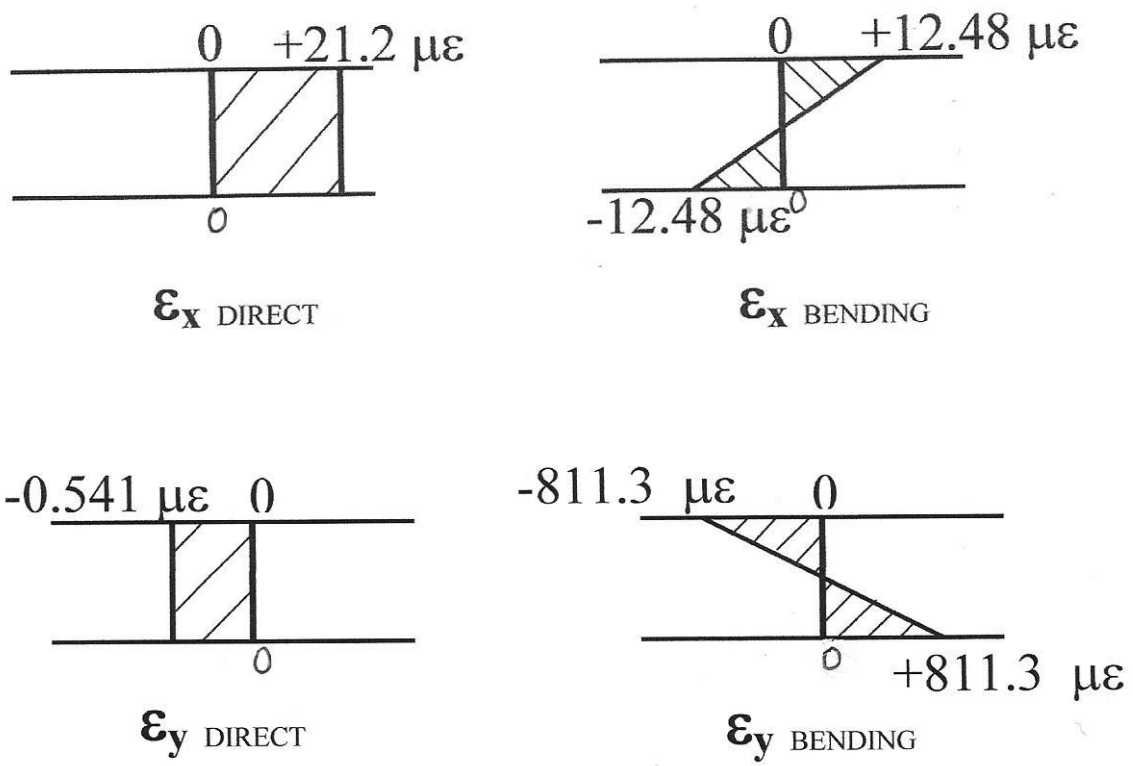

(iii)

Mid-plane (direct) stress:

$$(\sigma)_{\text{DIRECT}} = (Q^*)(\varepsilon^o) \qquad \text{layer dependent}$$

Layer 1

$$(\sigma)_{0\ \text{DIR}} = \begin{pmatrix} 180.7 & 2.41 & 0 \\ 2.41 & 8.032 & 0 \\ 0 & 0 & 5 \end{pmatrix}\begin{pmatrix} 21.21 \\ -0.5414 \\ 0 \end{pmatrix} = \begin{pmatrix} 3833 \\ 46.79 \\ 0 \end{pmatrix} \text{ kPa}$$

Layer 2

$$(\sigma)_{90\ \text{DIR}} = \begin{pmatrix} 8.032 & 2.41 & 0 \\ 2.41 & 180.7 & 0 \\ 0 & 0 & 5 \end{pmatrix}\begin{pmatrix} 21.21 \\ -0.5414 \\ 0 \end{pmatrix} = \begin{pmatrix} 169.1 \\ -46.79 \\ 0 \end{pmatrix} \text{ kPa}$$

Due to symmetry, layers 4 and 3 will be as for 1 and 2 respectively.

© Carl Ross, John Bird & Andrew Little Published by Taylor and Francis

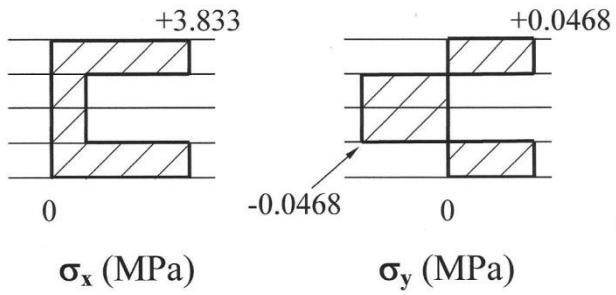

Bending stress:

$$(\sigma)_{0\ \text{BENDING}} = z(Q^*)_0(\kappa)$$

$$(\sigma)_{90\ \text{BENDING}} = z(Q^*)_{90}(\kappa)$$

This describes a linear variation of stress through the cross-section, with a different constant of proportionality for each layer (e.g. 0° and 90°).

$$(\sigma)_{0\ \text{BENDING}} = z\begin{pmatrix} 180.7 & 2.41 & 0 \\ 2.41 & 8.032 & 0 \\ 0 & 0 & 5 \end{pmatrix}\begin{pmatrix} -49.14 \\ 3245 \\ 0 \end{pmatrix}$$

$$(\sigma)_{0\ \text{BENDING}} = z\begin{pmatrix} -1059 \\ 25950 \\ 0 \end{pmatrix}\ \text{kPa}$$

$$(\sigma)_{90\ \text{BENDING}} = z\begin{pmatrix} 8.032 & 2.41 & 0 \\ 2.41 & 180.7 & 0 \\ 0 & 0 & 5 \end{pmatrix}\begin{pmatrix} -49.14 \\ 3245 \\ 0 \end{pmatrix}$$

$$(\sigma)_{90\ \text{BENDING}} = z\begin{pmatrix} 7426 \\ 586300 \\ 0 \end{pmatrix}\ \text{kPa}$$

<u>Top of layer 1:</u>

z = – 0.25 mm (θ = 0°)

$$(\sigma)_{0\ \text{BEND}} = (-0.25)\begin{pmatrix} \mathbf{-1059} \\ \mathbf{25950} \\ \mathbf{0} \end{pmatrix} = \begin{pmatrix} \mathbf{+264.8} \\ \mathbf{-6488} \\ \mathbf{0} \end{pmatrix}\ \mathbf{kPa}$$

<u>Top of layer 2:</u>

© Carl Ross, John Bird & Andrew Little Published by Taylor and Francis

z = – 0.125 mm (θ = 90°)

$$(\sigma)_{90\ \mathrm{BEND}} = (-\mathbf{0.125})\begin{pmatrix} \mathbf{7426} \\ \mathbf{586300} \\ \mathbf{0} \end{pmatrix} = \begin{pmatrix} \mathbf{-928.3} \\ \mathbf{-73290} \\ \mathbf{0} \end{pmatrix} \ \mathbf{kPa}$$

(iv)

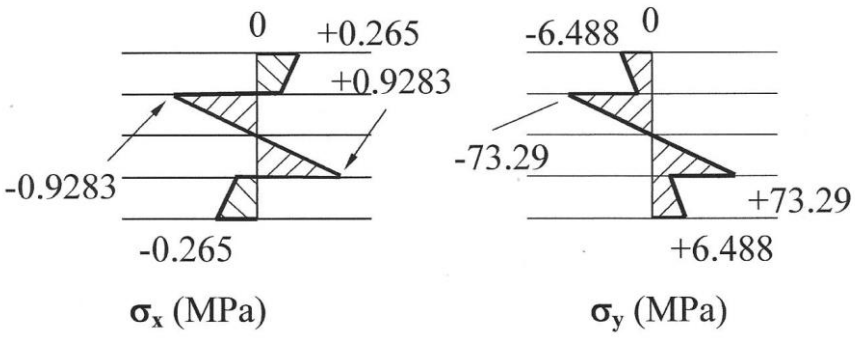

5. Show, using the ABD matrix given in Problem 4, that the abdh matrix for the laminate is as given in Problem 4. Note that (B) = 0, hence:

$$(b) = (h) = 0 \qquad (A) = (a)^{-1} \qquad (d) = (D)^{-1}$$

$$(A) = \begin{pmatrix} 47.19 & 1.205 & 0 \\ 1.205 & 47.19 & 0 \\ 0 & 0 & 2.5 \end{pmatrix} \ \text{in kN/mm}$$

$$(A)^{-1} = \frac{(A)^{a}}{|A|} = \frac{(A)^{C^{T}}}{|A|}$$

$$[A]^{C} = \begin{pmatrix} +\begin{vmatrix} 47.19 & 0 \\ 0 & 2.5 \end{vmatrix} & -\begin{vmatrix} 1.205 & 0 \\ 0 & 2.5 \end{vmatrix} & +\begin{vmatrix} 1.205 & 47.19 \\ 0 & 0 \end{vmatrix} \\ -\begin{vmatrix} 1.205 & 0 \\ 47.19 & 2.5 \end{vmatrix} & +\begin{vmatrix} 47.19 & 0 \\ 0 & 2.5 \end{vmatrix} & -\begin{vmatrix} 47.19 & 1.205 \\ 0 & 0 \end{vmatrix} \\ +\begin{vmatrix} 1.205 & 0 \\ 47.19 & 0 \end{vmatrix} & -\begin{vmatrix} 47.19 & 0 \\ 1.205 & 0 \end{vmatrix} & +\begin{vmatrix} 47.19 & 1.205 \\ 1.205 & 47.19 \end{vmatrix} \end{pmatrix}$$

$$(A)^{C} = \begin{pmatrix} 118.0 & -3.013 & 0 \\ -3.013 & 118.0 & 0 \\ 0 & 0 & 2225 \end{pmatrix}$$

© Carl Ross, John Bird & Andrew Little Published by Taylor and Francis

$$(A)^{C^T} = \begin{pmatrix} 118.0 & -3.013 & 0 \\ -3.013 & 118.0 & 0 \\ 0 & 0 & 2225 \end{pmatrix}$$

$$|A| = 47.19(118.0) - 1.205(3.013) + 0 = 5565$$

$$(a) = (A)^{-1} = \frac{1}{5565}\begin{pmatrix} 118.0 & -3.013 & 0 \\ -3.013 & 118.0 & 0 \\ 0 & 0 & 2225 \end{pmatrix}$$

$$(\mathbf{a}) = \begin{pmatrix} \mathbf{0.02120} & \mathbf{-0.0005414} & \mathbf{0} \\ \mathbf{-0.0005414} & \mathbf{0.02120} & \mathbf{0} \\ \mathbf{0} & \mathbf{0} & \mathbf{0.400} \end{pmatrix} \quad \textbf{in mm/kN}$$

$$(D) = \begin{pmatrix} 1658 & 25.1 & 0 \\ 25.1 & 308.5 & 0 \\ 0 & 0 & 52.08 \end{pmatrix} \text{ N mm}$$

$$(D)^{-1} = \frac{(D)^a}{|D|} = \frac{(D)^{C^T}}{|D|}$$

$$(D)^C = \begin{pmatrix} +\begin{vmatrix} 308.5 & 0 \\ 0 & 52.08 \end{vmatrix} & -\begin{vmatrix} 25.1 & 0 \\ 1658 & 52.08 \end{vmatrix} & +\begin{vmatrix} 25.1 & 308.5 \\ 0 & 0 \end{vmatrix} \\ -\begin{vmatrix} 25.1 & 0 \\ 0 & 520.8 \end{vmatrix} & +\begin{vmatrix} 1658 & 0 \\ 0 & 52.08 \end{vmatrix} & -\begin{vmatrix} 1658 & 25.1 \\ 0 & 0 \end{vmatrix} \\ +\begin{vmatrix} 25.1 & 0 \\ 308.5 & 0 \end{vmatrix} & -\begin{vmatrix} 1658 & 0 \\ 25.1 & 0 \end{vmatrix} & +\begin{vmatrix} 1658 & 25.1 \\ 25.1 & 308.5 \end{vmatrix} \end{pmatrix}$$

Due to symmetry

$$(D)^a = (D)^{C\,T} = \begin{pmatrix} 16070 & -1307 & 0 \\ -1307 & 86350 & 0 \\ 0 & 0 & 510900 \end{pmatrix}$$

$$|D| = +1658(16070) + (25.1)(-1307) + 0$$

$$|D| = 26.61 \times 10^6$$

$$(d) = (D)^{-1} = \frac{1}{26.61 \times 10^6}\begin{pmatrix} 16070 & -1307 & 0 \\ -1307 & 86350 & 0 \\ 0 & 0 & 510900 \end{pmatrix}$$

© Carl Ross, John Bird & Andrew Little Published by Taylor and Francis

$$(\mathbf{d}) = \begin{pmatrix} 603.9 & -49.11 & 0 \\ -49.11 & 3245 & 0 \\ 0 & 0 & 19200 \end{pmatrix} \times 10^{-6} \ \text{in mm}^{-1}\text{N}^{-1}$$

© Carl Ross, John Bird & Andrew Little Published by Taylor and Francis