ODD AND EVEN NUMBERS

White Rose Maths

GET READY

White Rose Maths

1)

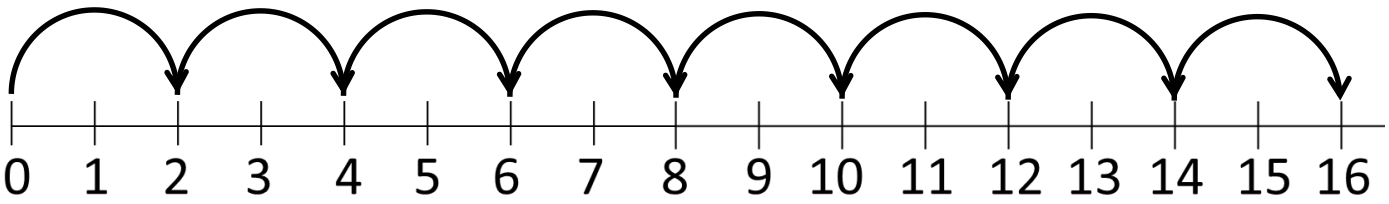

Follow the jumps and count along the number line.

2) What do you notice?

3)

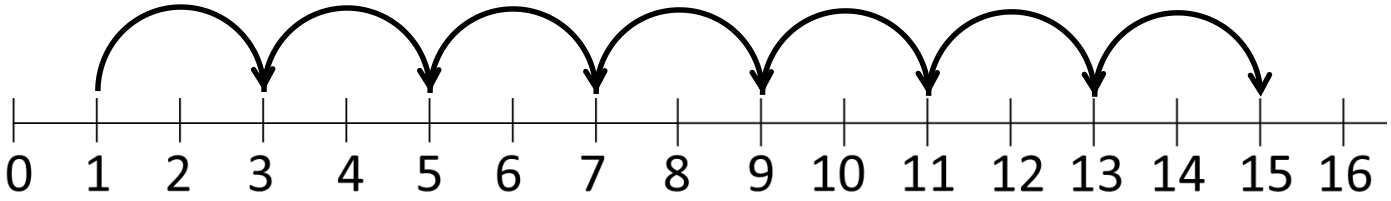

Follow the jumps and count along the number line.

4) What do you notice this time?

1)

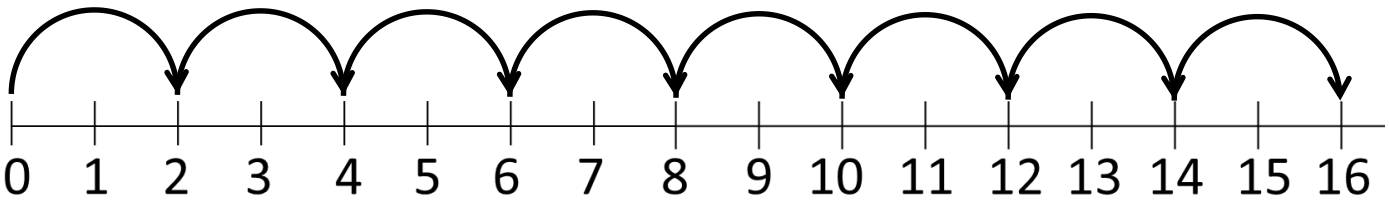

Follow the jumps and count along the number line.

2) What do you notice?

3)

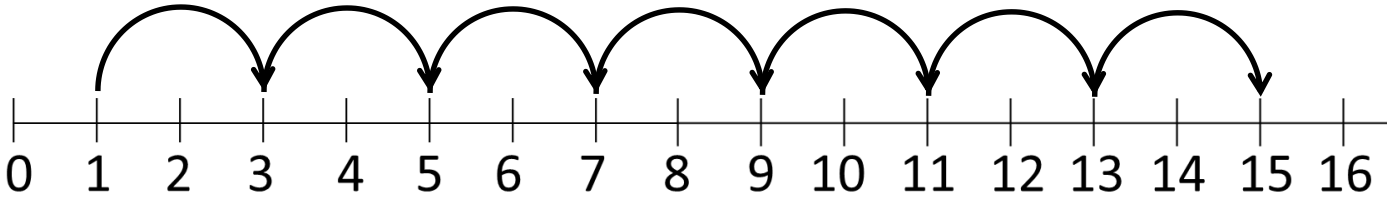

Follow the jumps and count along the number line.

4) What do you notice this time?

LET'S LEARN

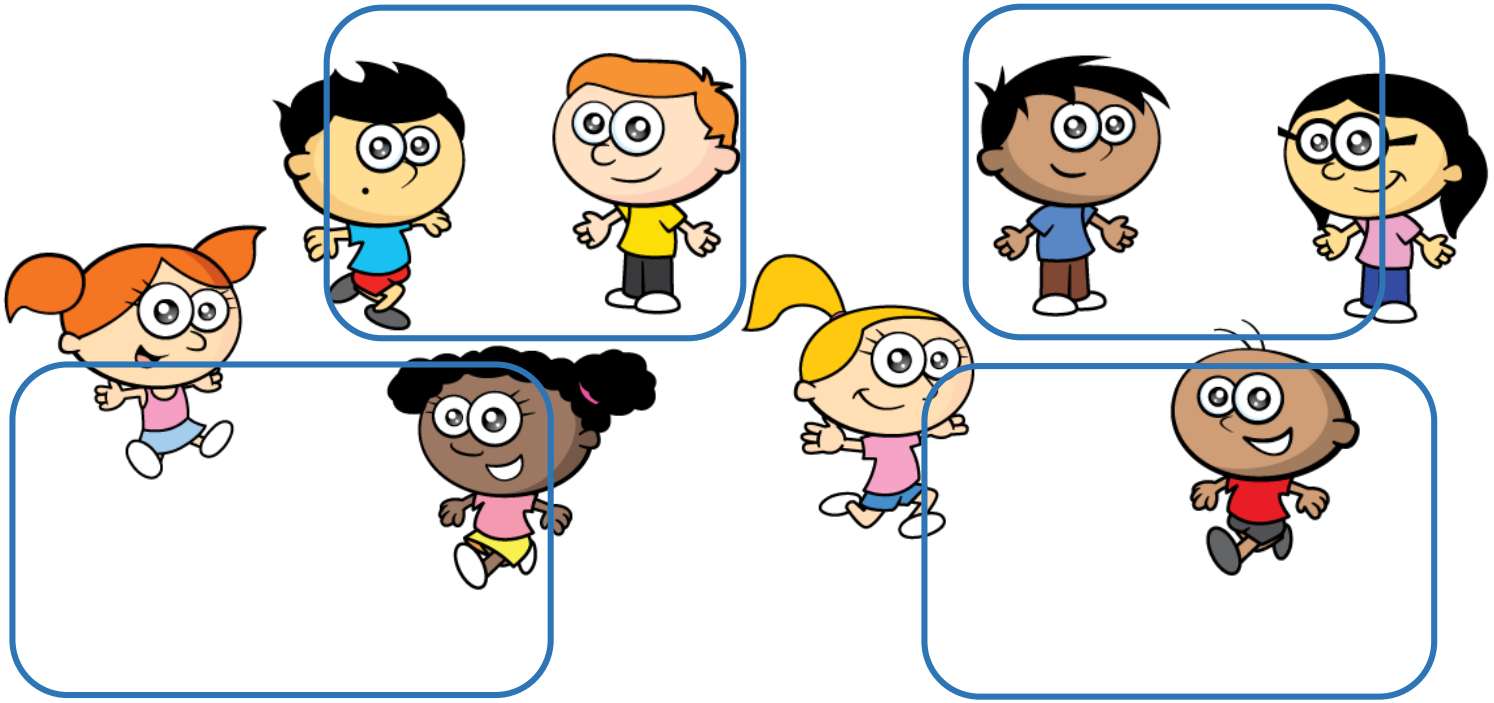

The children are playing a game.
They need to get into pairs.

Do we have an odd amount of children or an even amount of children?

Jack has to go.

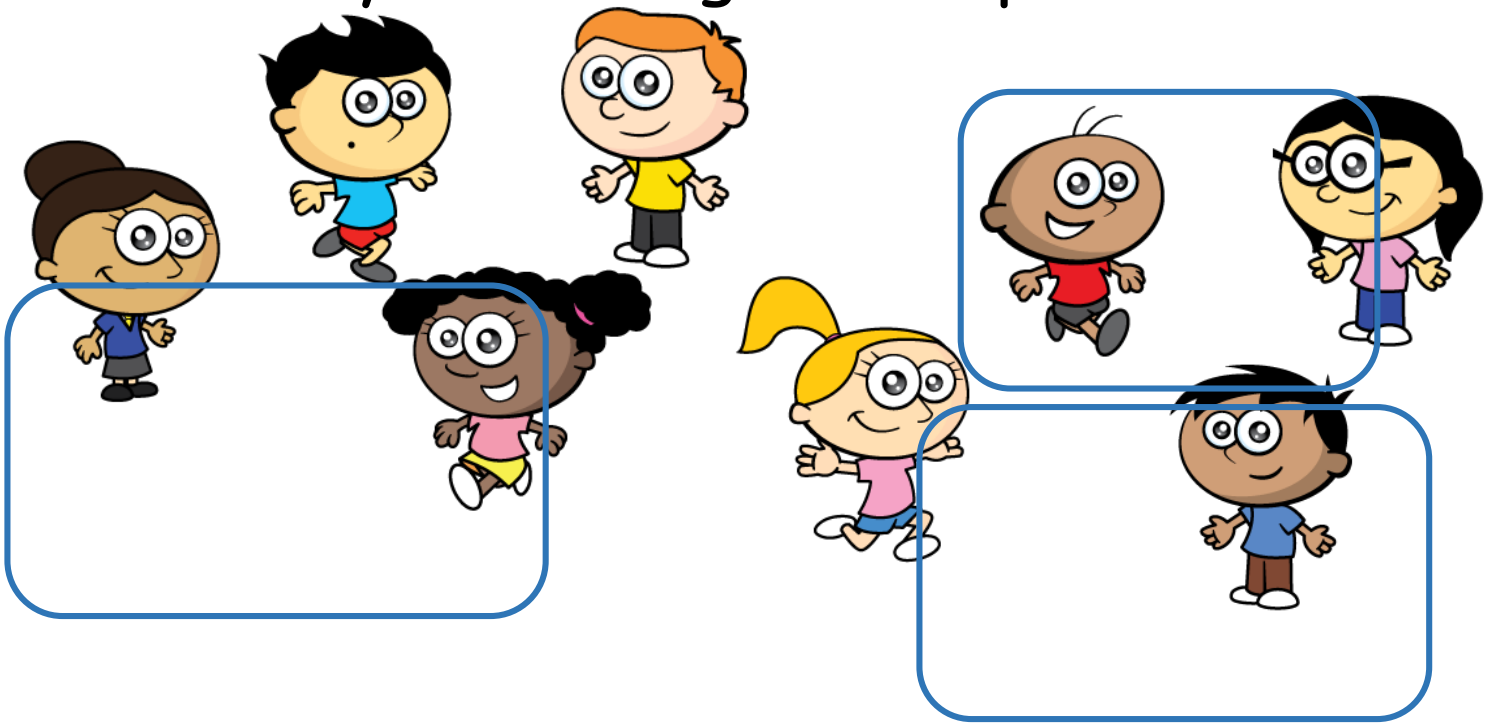

The children continue playing.
They need to get into pairs.

Do we have an odd amount of children
or an even amount of children?

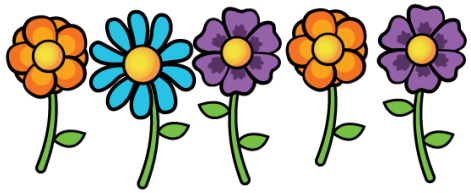

Here are 5 flowers.

Have a think

Can the flowers be shared equally between 2 pots.

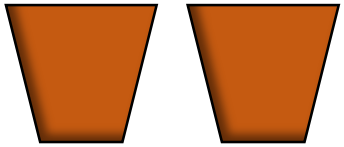

Here are 5 flowers.

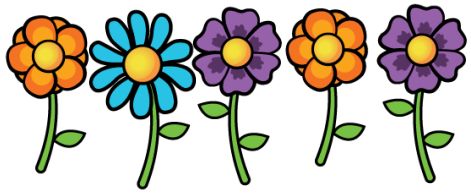

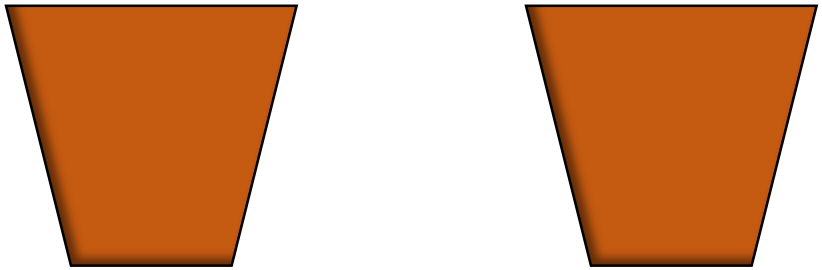

The flowers cannot be shared equally between 2 pots.

5 is an odd number.

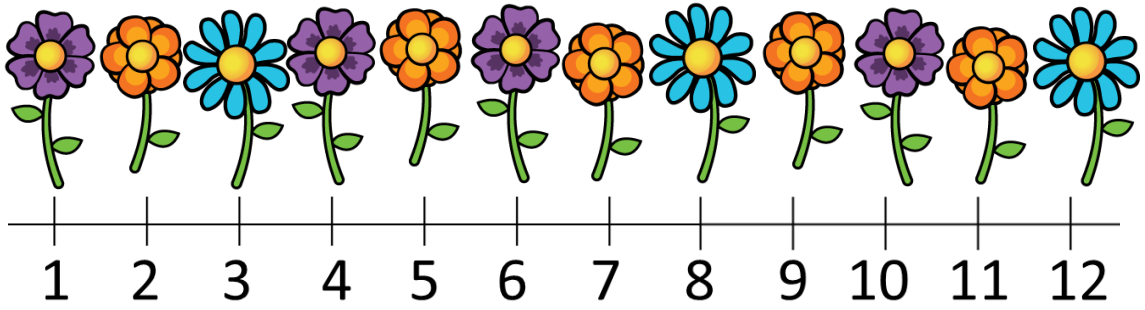

Here are 12 flowers.

The flowers can be shared equally between 2 pots.

12 is an even number.

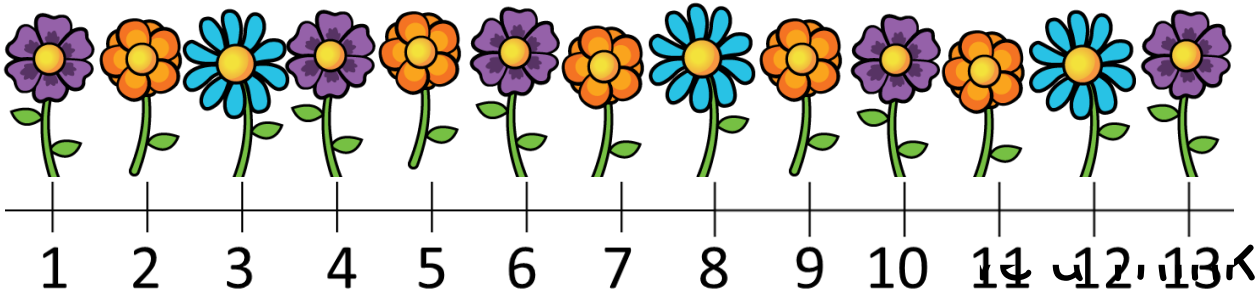

What if we had 13 flowers? odd

What if we had 14 flowers? even

What if we had 15 flowers? odd

What if we had 16 flowers? even

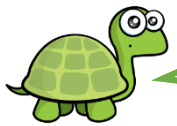

I know 10 is an even number but I can't split this 10 into 2 equal pieces, it's too tough!

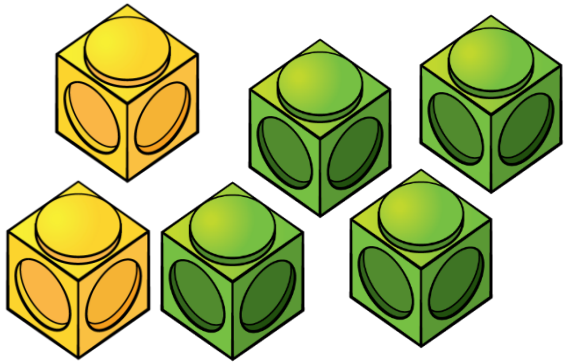

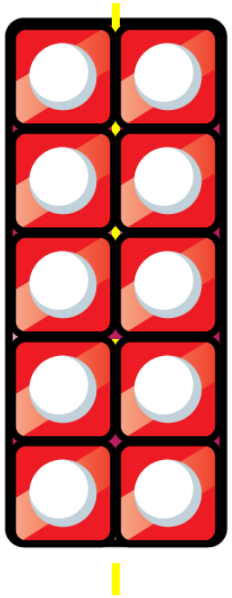

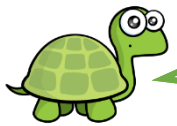

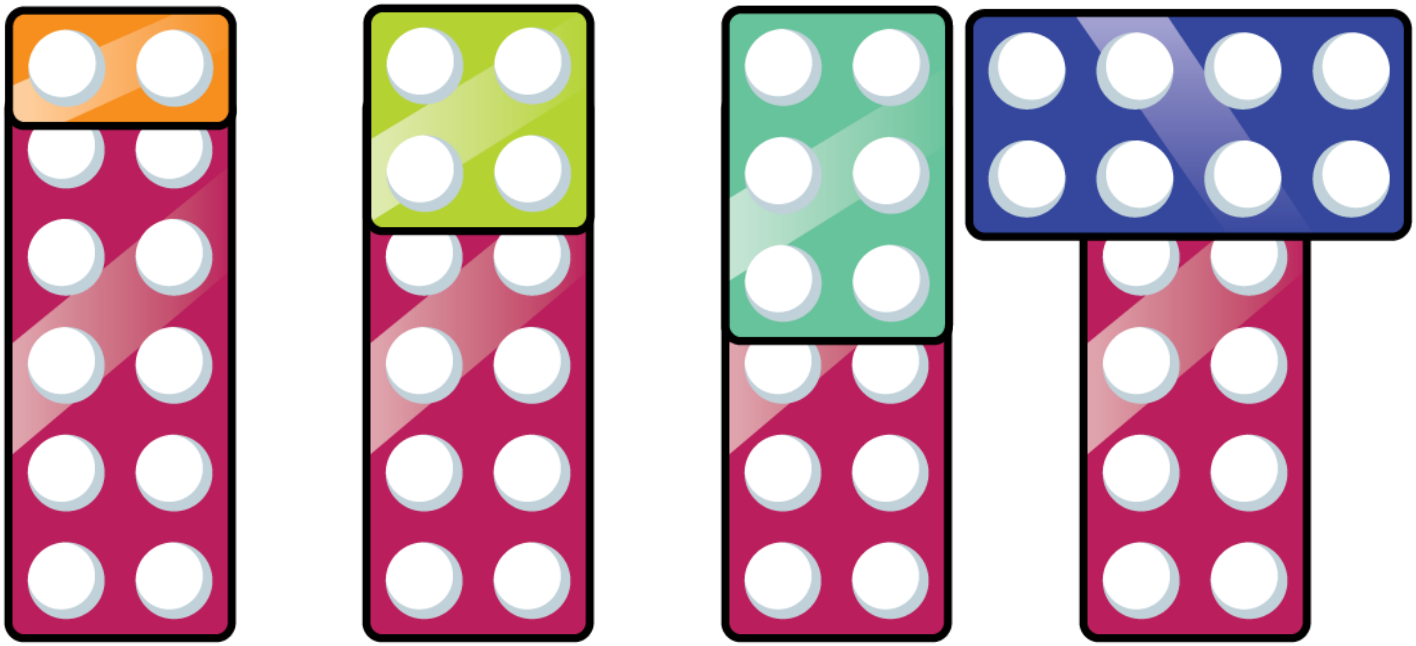

If I add any of these pieces, is my number still even?

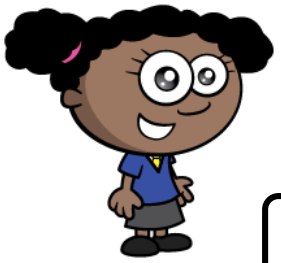

Whitney is making a number pattern.

Have a think

□, □, 6, 8, 10, 12, □, □, □,

Which numbers greater than 40 could be in the pattern?

42, 44, 46, 48, 50...